mathskills4kids

Name: ..... Class: .....

How to find the next shape in a repeating pattern

Find the missing shapes in the following patterns.

1. ♡ ☆ ♡ ☆ ♡ ☆ ..... ☆

2. ☾ ○ ○ ☾ ..... ○ ☾ ○ ○

3. ♡ ♡ ☆ ♡ ♡ ..... ♡ ♡ ☆

4. ☾ ..... ○ ..... ☾ ☾ ○ ○ ☾ ☾ ○ ○

5. ☆ ☆ ☾ ☆ ☆ ☾ .... ☾

6. ○ ♡ ○ ..... ○ ♡ ○ ♡

7. ☆ ☆ ☾ ☾ ☆ ☆ ..... ☾ ..... ☆ ☾ ☾

8. ○ ☆ ☆ ○ ☆ ☆ ..... ☆ .....

© http://mathskills4kids.com

Solution

mathskills4kids

Name: ..... Class: .....

How to find the next shape in a repeating pattern

Find the missing shapes in the following patterns.

1. 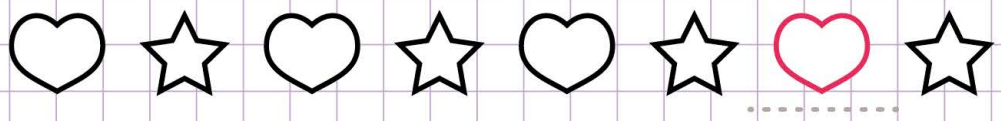

2. 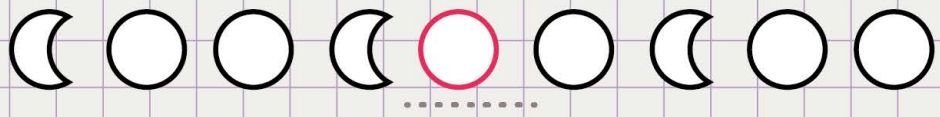

3. 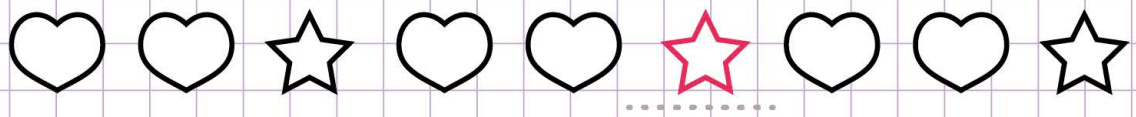

4. 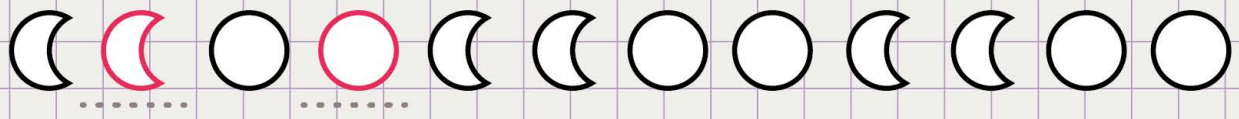

5. 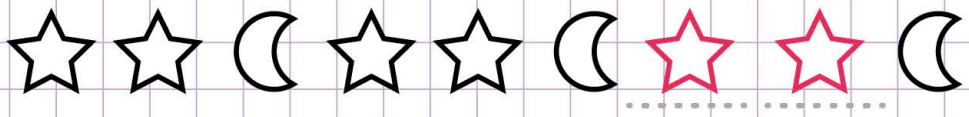

6. 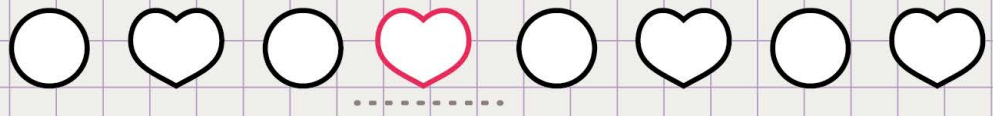

7. 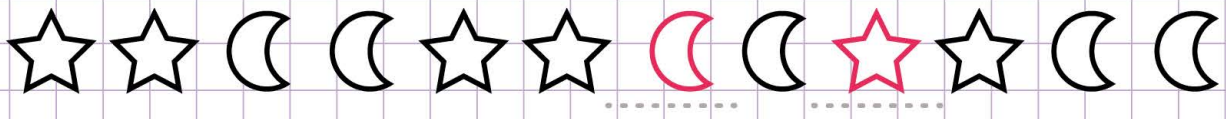

8. 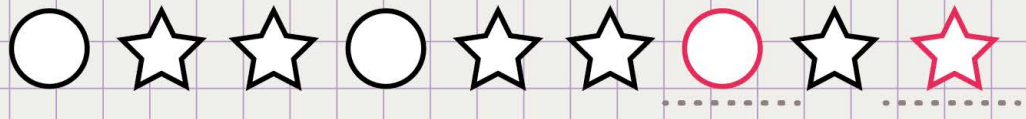

© http://mathskills4kids.com