mathskills4kids

Name: ..... Class: .....

Finding the next row in a growing pattern

Complete the growing patterns below.

1.

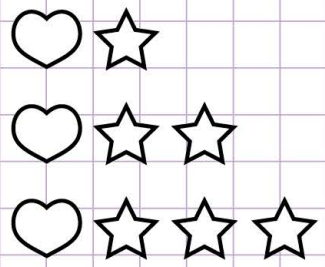

2.

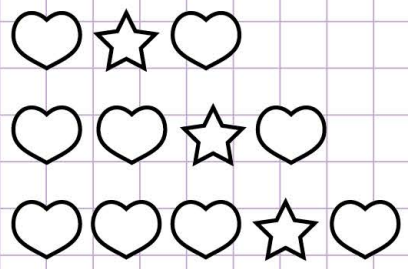

3.

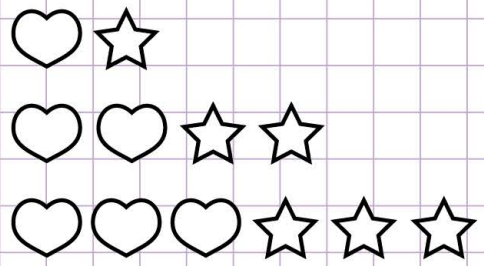

4.

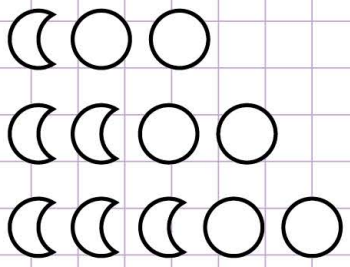

5.

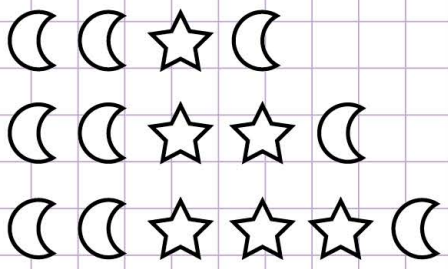

6.

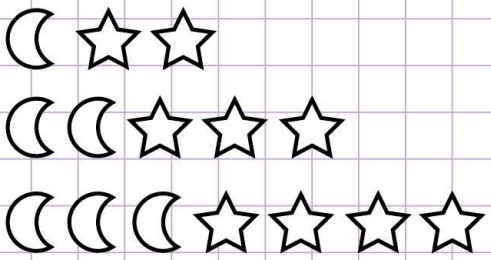

© http://mathskills4kids.com

Solution

mathskills4kids

Name: ..... Class: .....

Finding the next row in a growing pattern

Complete the growing patterns below.

1.

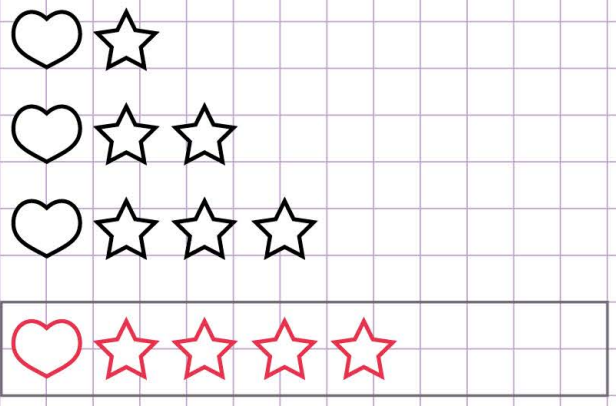

2.

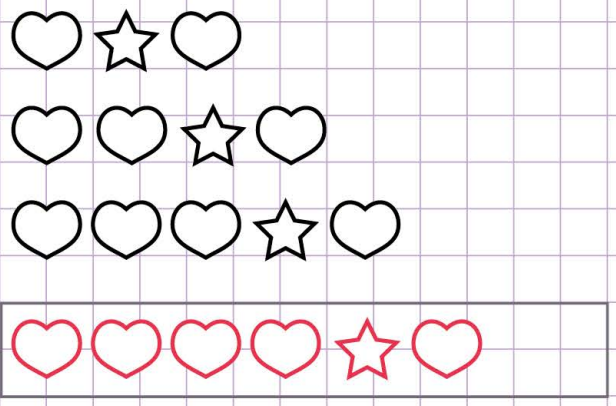

3.

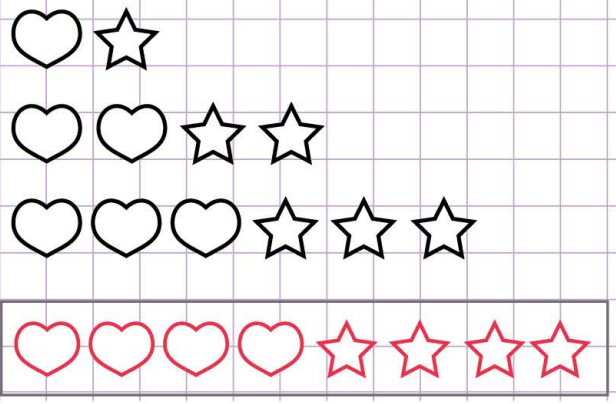

4.

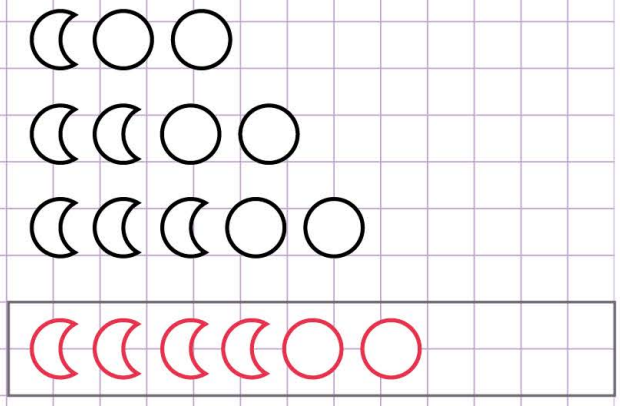

5.

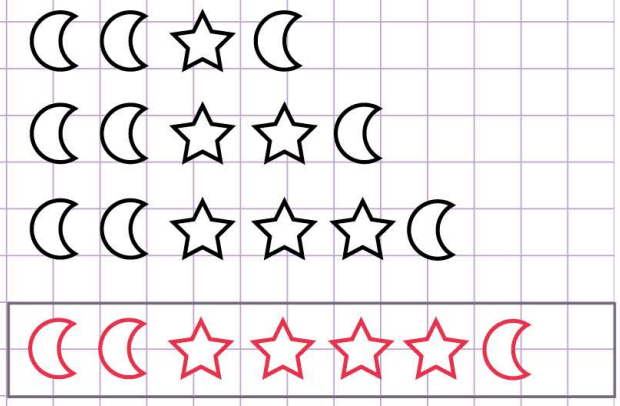

6.

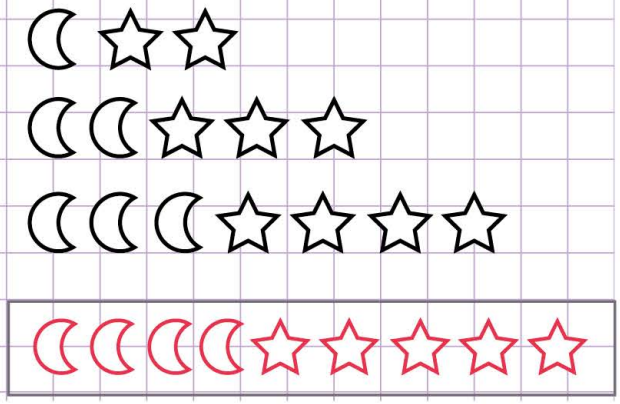

© http://mathskills4kids.com