mathskills4kids

Name: ..... Class: .....

Name the three dimensional shape

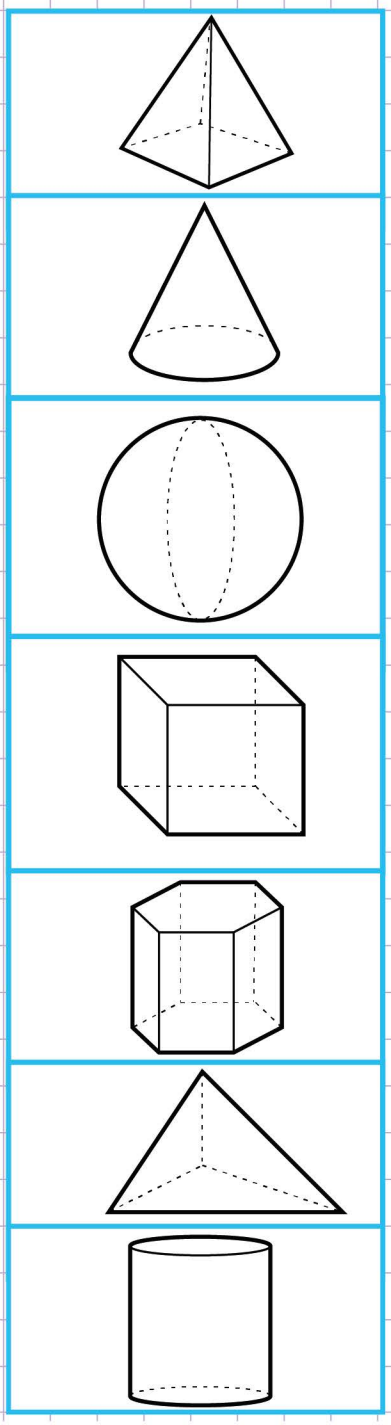

Use a line to match the name of a three – dimensional shape to it correct shape.

- Triangular prism
- Pyramid
- Cube
- Sphere
- Cone
- Hexagonal prism
- Triangular prism
- Cylinder

© http://mathskills4kids.com

Solution

mathskills4kids

Name: ..... Class: .....

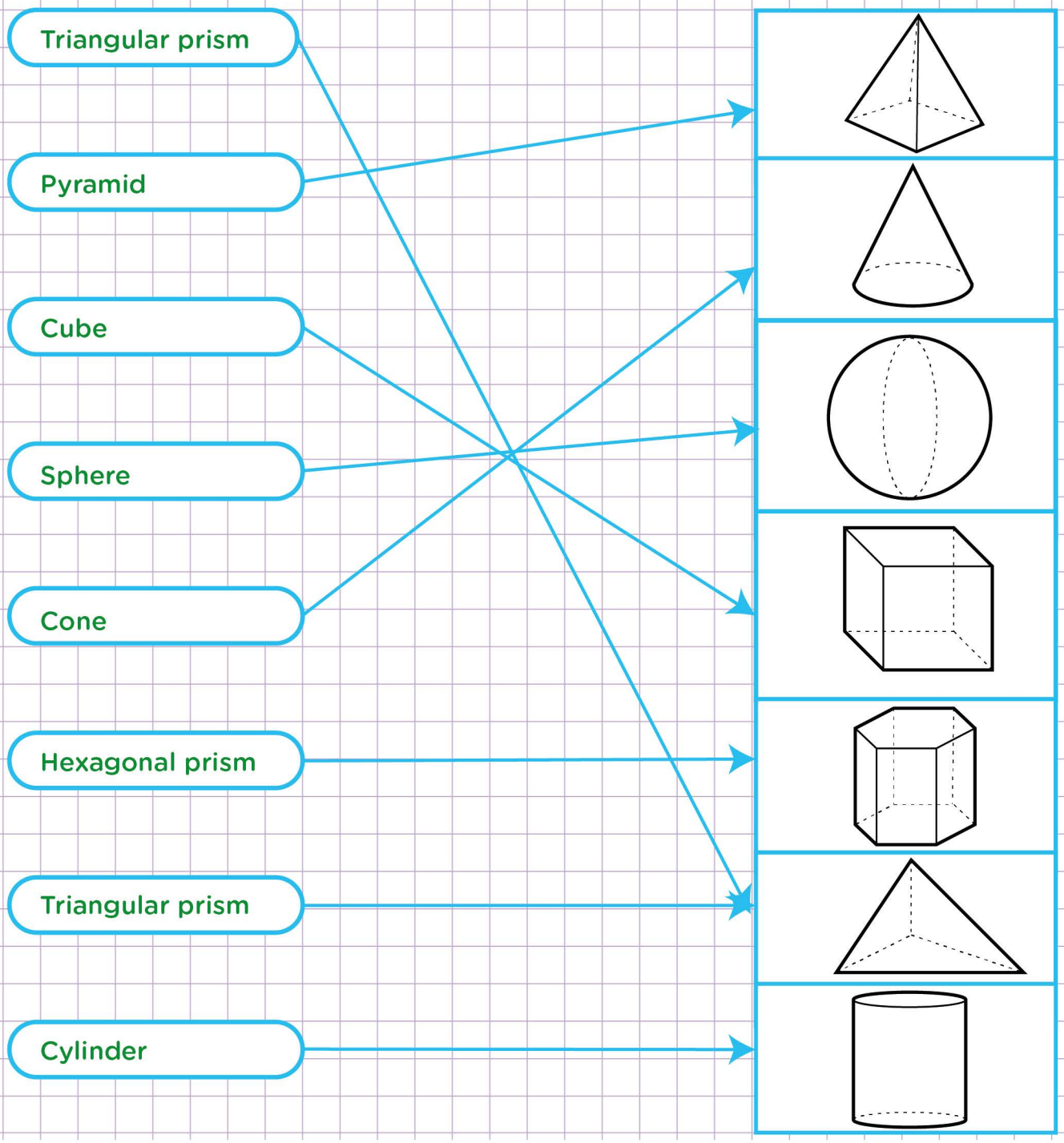

Name the three dimensional shape

Use a line to match the name of a three – dimensional shape to it correct shape.

© http://mathskills4kids.com