mathskills4kids

Name: ..... Class: .....

What shapes comes next in the pattern

Complete the following patterns with the correct shapes.

1. 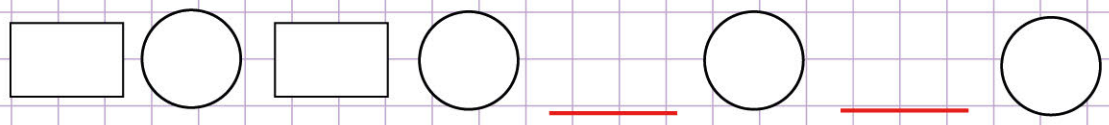

2. 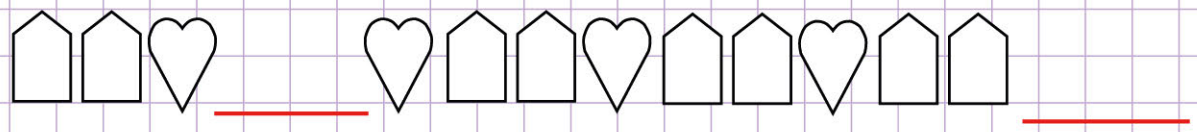

3. 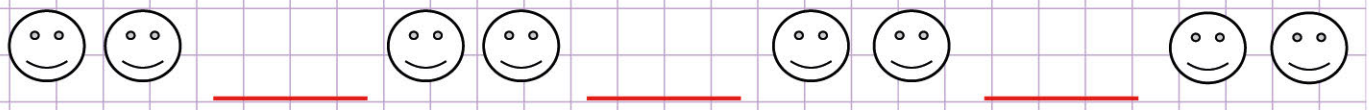

4. 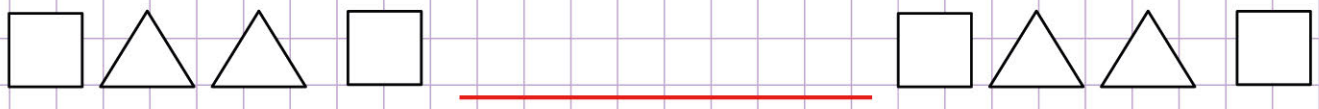

© http://mathskills4kids.com

Solution

mathskills4kids

Name: ..... Class: .....

What shapes comes next in the pattern

1. 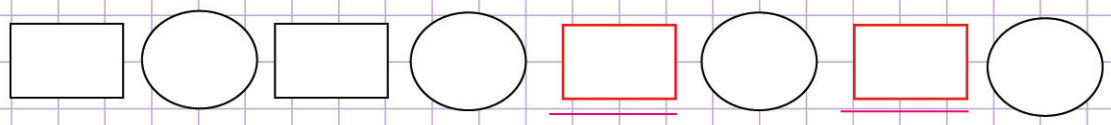

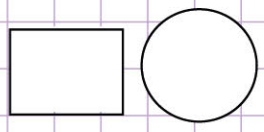

Let's first of all find the paltern. Notice that, this paltern repeats over and over in the same order.

So, if you look closely, you'll see that the next missing shapes are 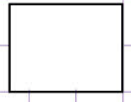 and 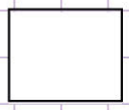 respectively

2. 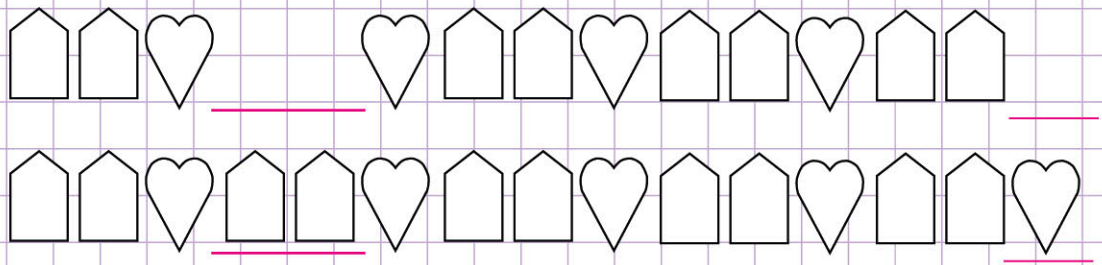

3. 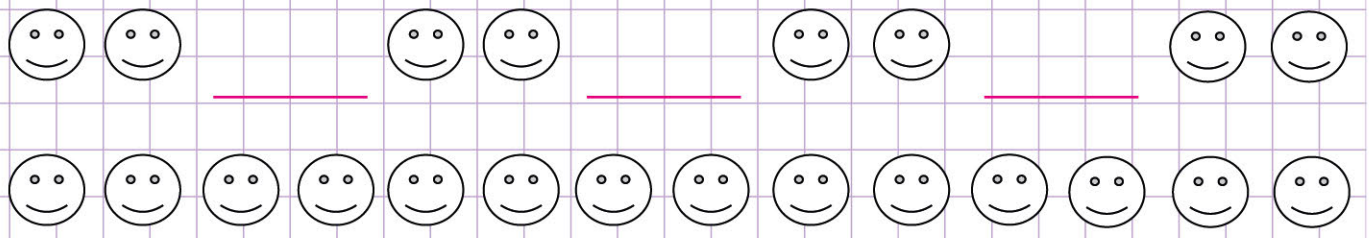

4. 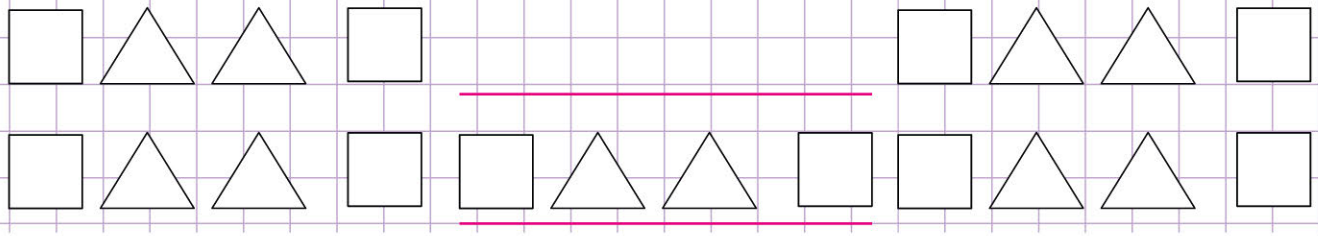

© http://mathskills4kids.com