Name: ..... Class: .....

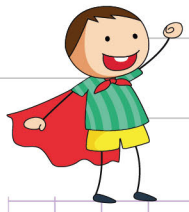

What percentage is illustrated ?

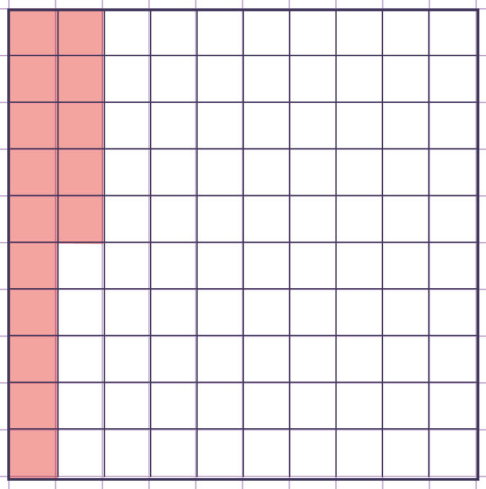

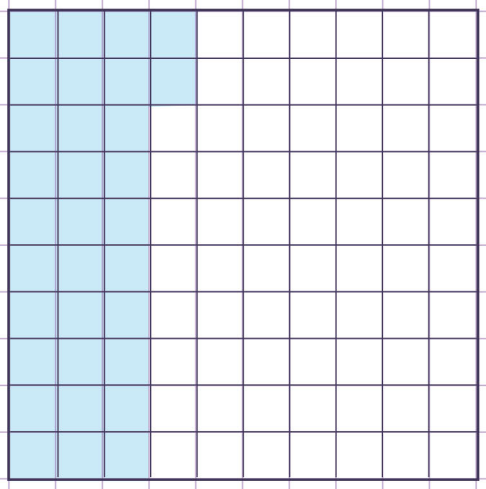

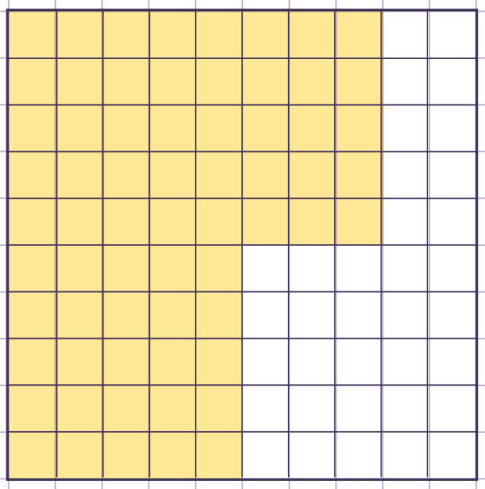

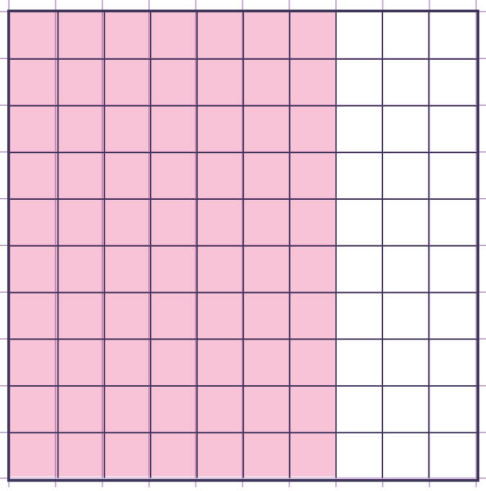

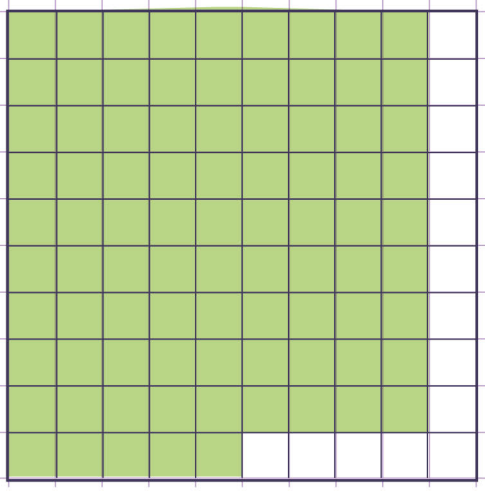

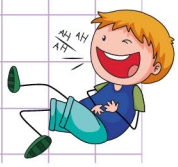

What percentage of the shapes below are shaded?
(Write your answer using a percent sign %)

© http://mathskills4kids.com

Solution

mathskills4kids

Name: ..... Class: .....

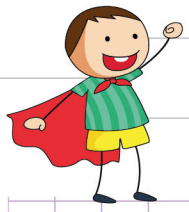

What percentage is illustrated ?

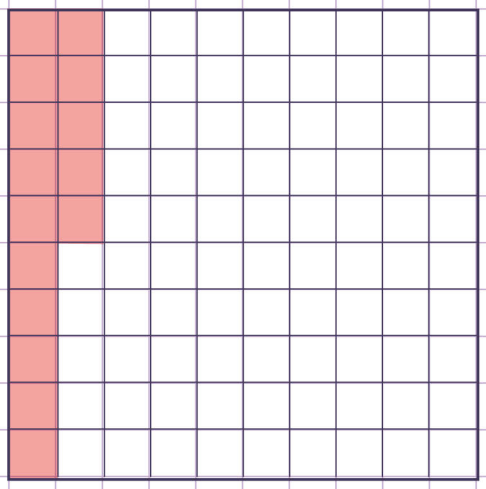

What percentage of the shapes below are shaded?
(Write your answer using a percent sign %)

Count the number of sections = 100 sections
count the number of shaded sections = 15 sections
Now, write 15 of the shaded sections out of 100 sections as a percentage

= 15%

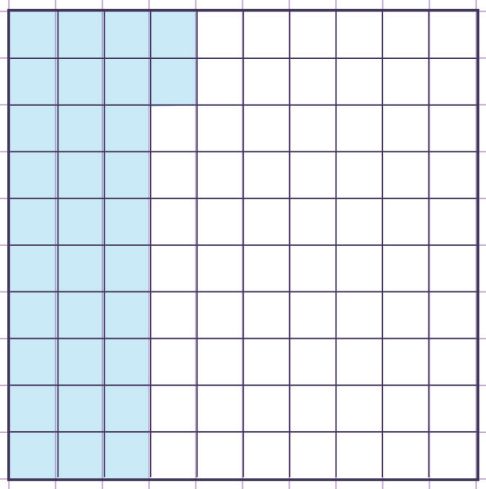

= 32%

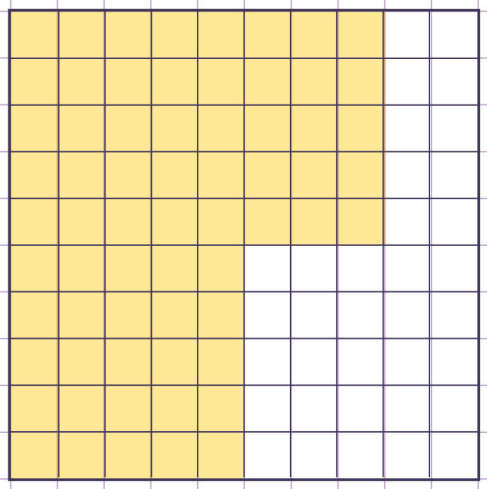

= 65%

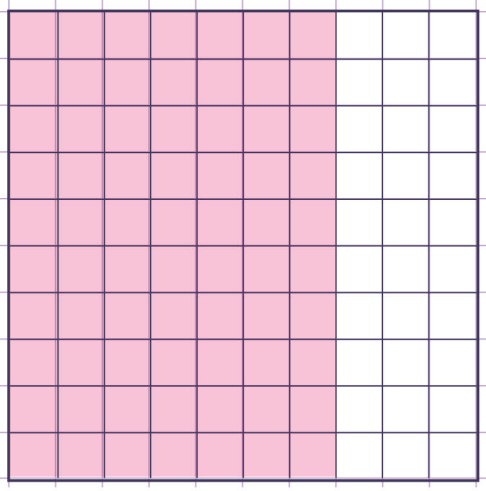

= 70%

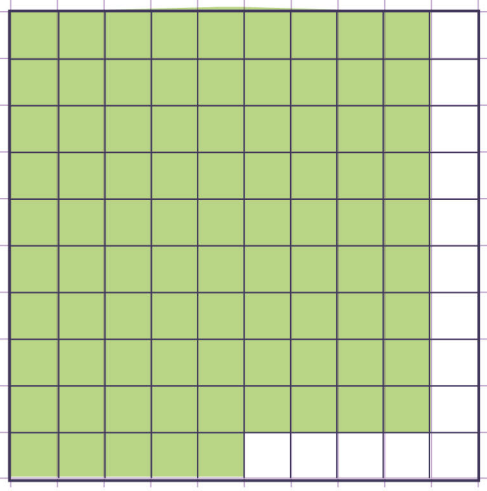

= 86%

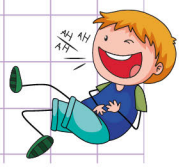

© http://mathskills4kids.com