mathskills4kids

Name: ..... Class: .....

Which decimal number is illustrated ?

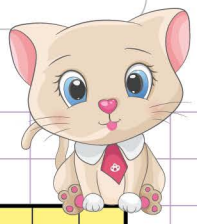

In each case tick and write the correct decimal answer in word.

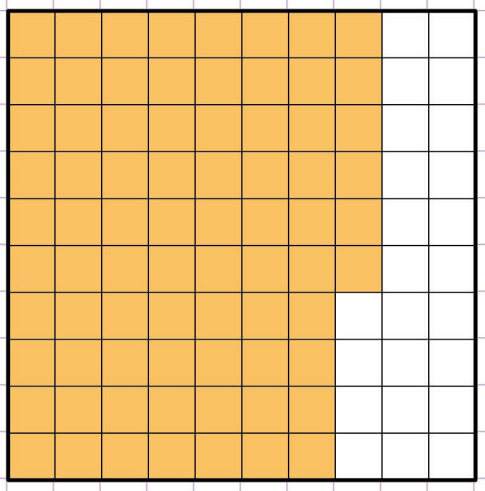

☐ 0.70 ☐ 0.76 ☐ 0.66

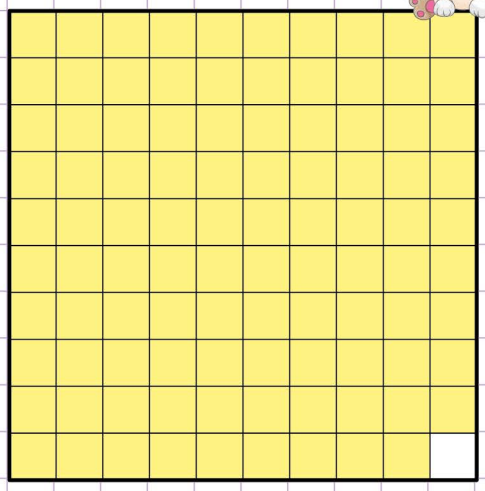

▸ This grid shows _____

☐ 0.90 ☐ 0.79 ☐ 0.99

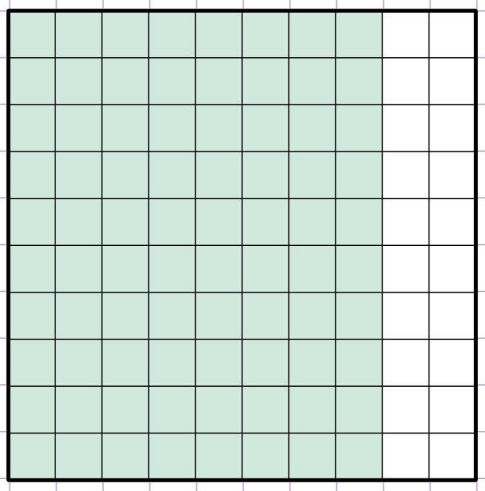

▸ This grid shows _____

☐ 0.8 ☐ 0.08 ☐ 0.7

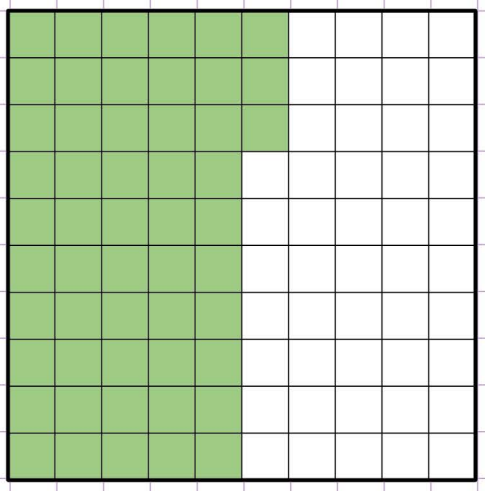

▸ This grid shows _____

☐ 0.53 ☐ 0.03 ☐ 1.53

▸ This grid shows _____

© http://mathskills4kids.com