mathskills4kids

Name: ..... Class: .....

Fractions: halves, thirds and fourths

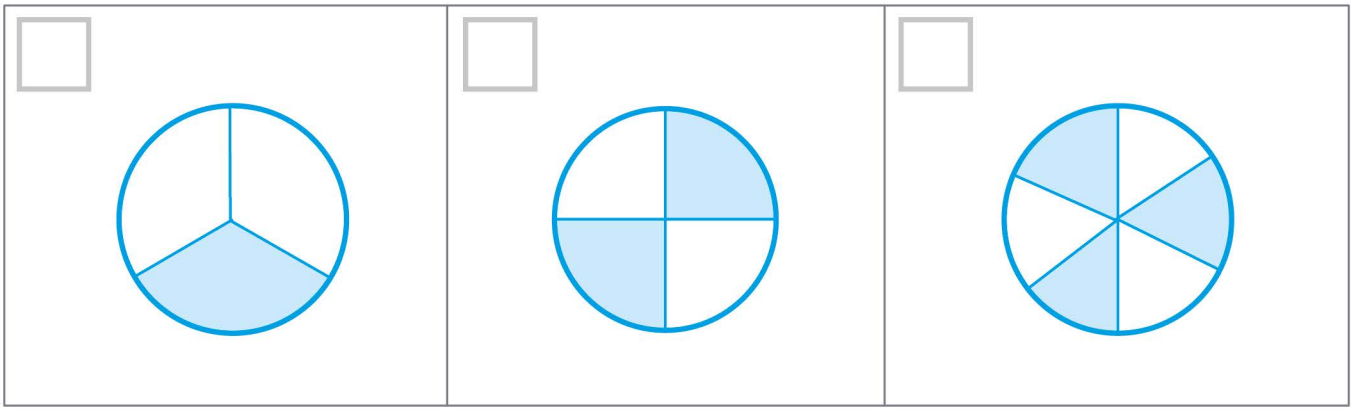

Wich shape shows thirds ?

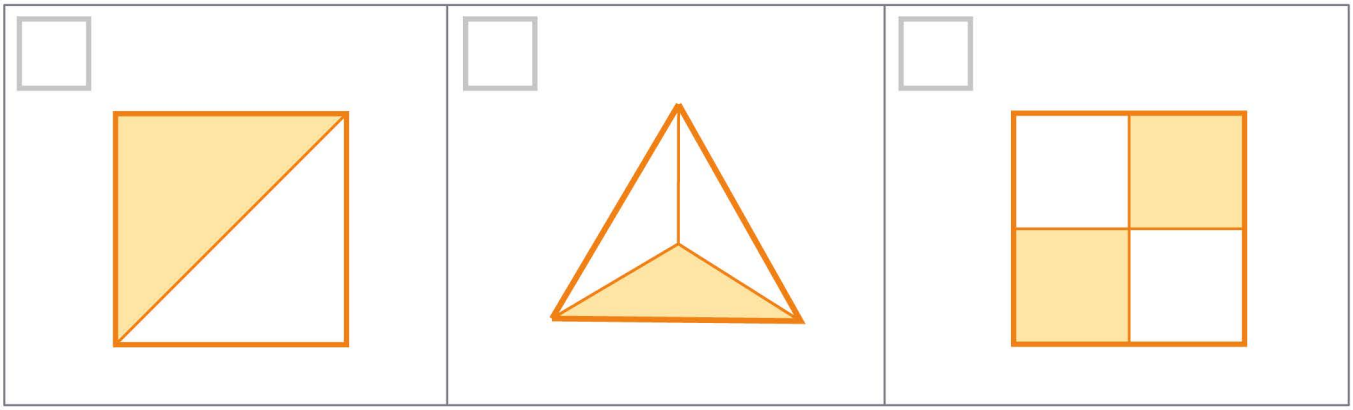

Wich shape shows halves ?

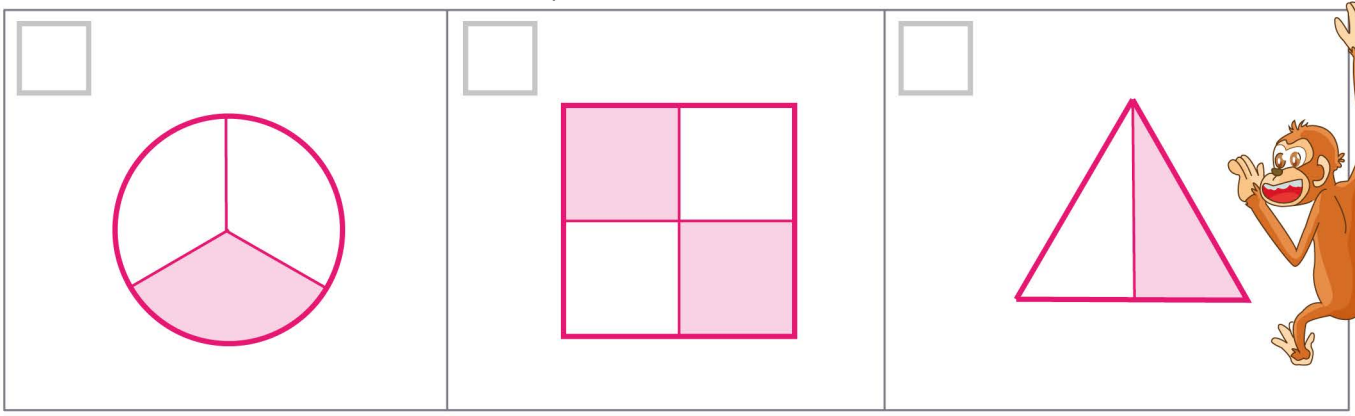

Wich shape shows fourths ?

© www.mathskills4kids.com

mathskills4kids

Name: ..... Class: .....

Fractions: halves, thirds and fourths

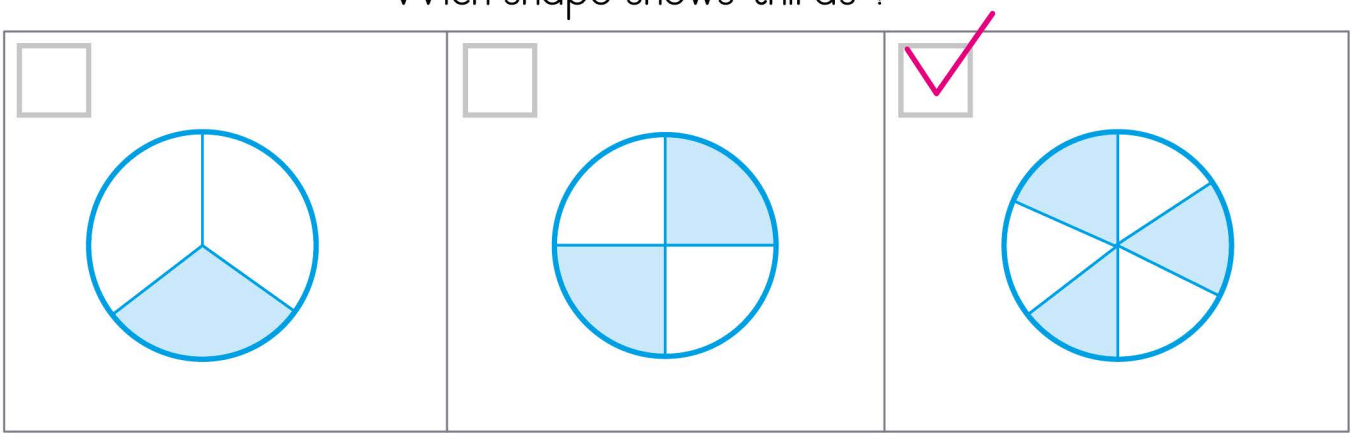

Wich shape shows thirds ?

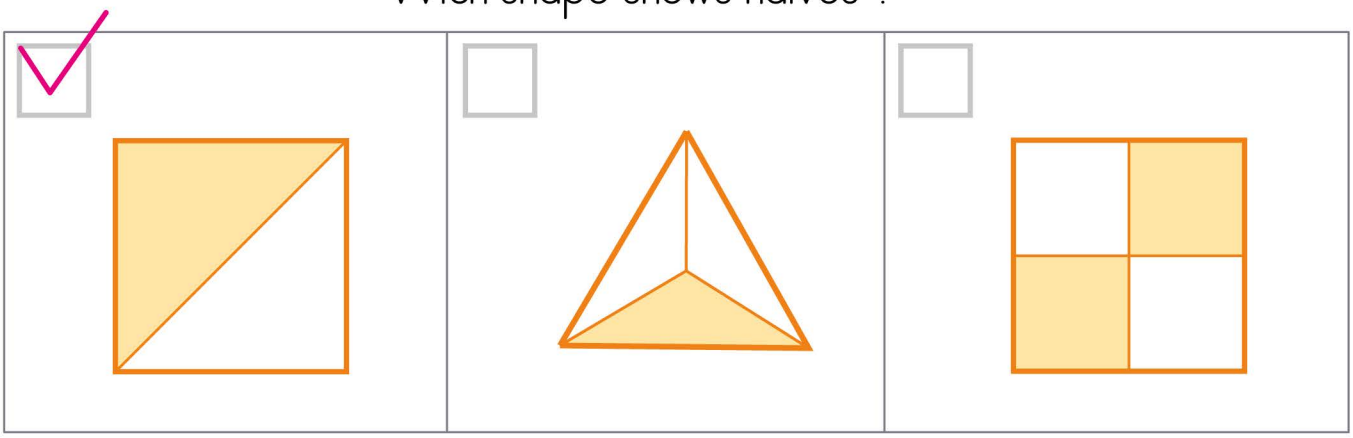

Wich shape shows halves ?

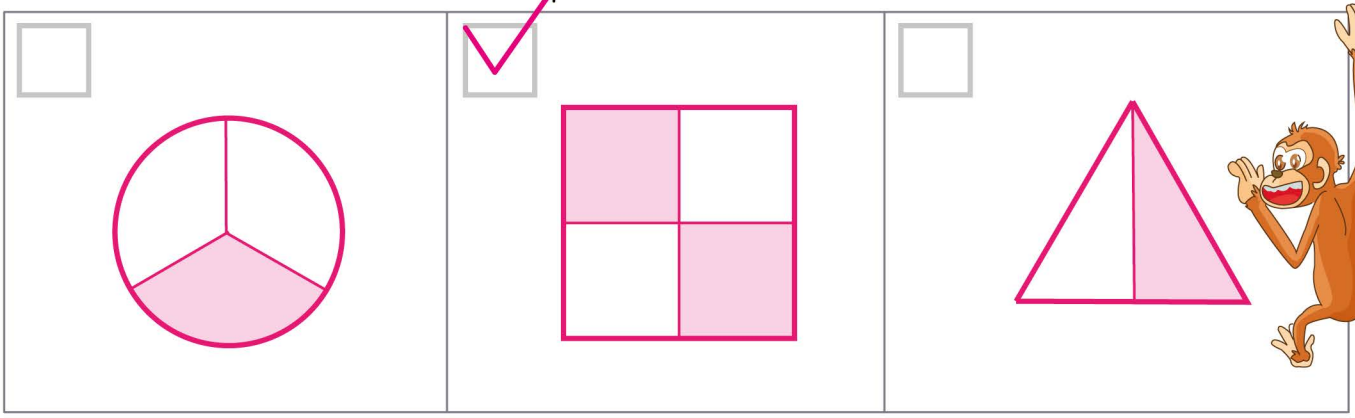

Wich shape shows fourths ?

© www.mathskills4kids.com