mathskills4kids

Name: ..... Class: .....

Counting to 20

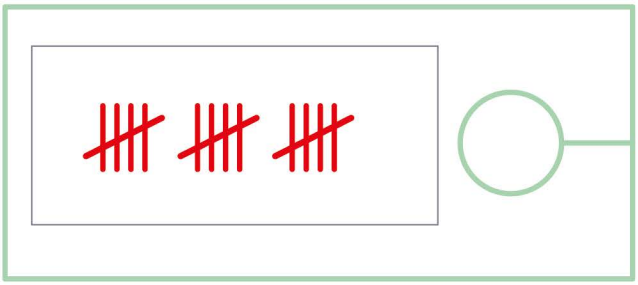

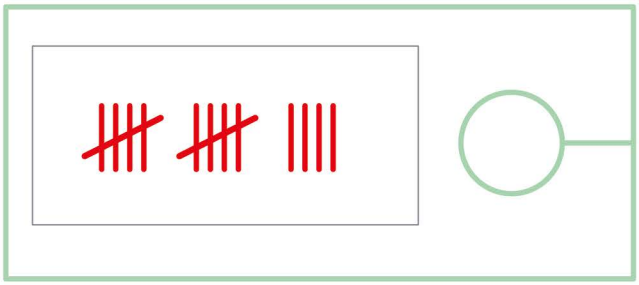

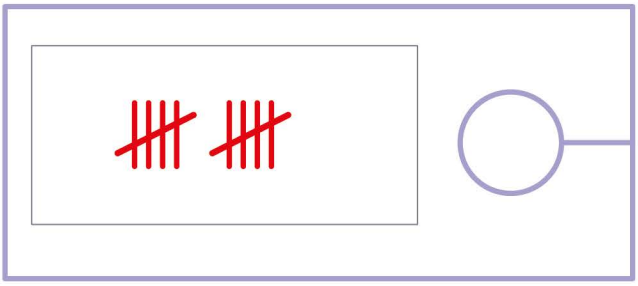

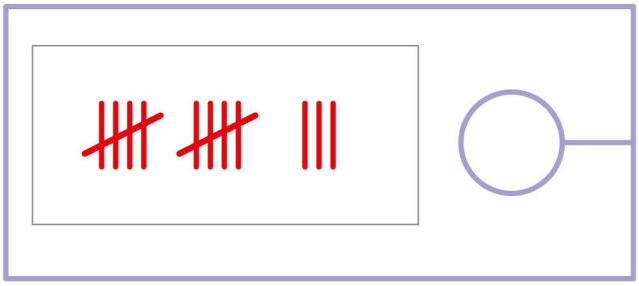

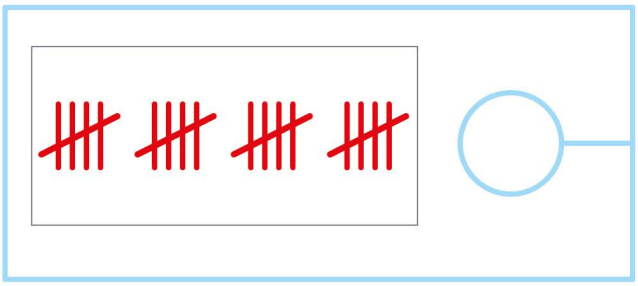

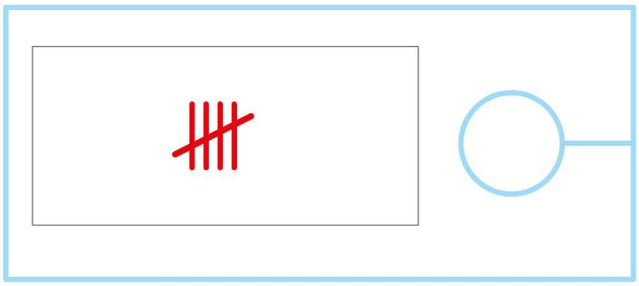

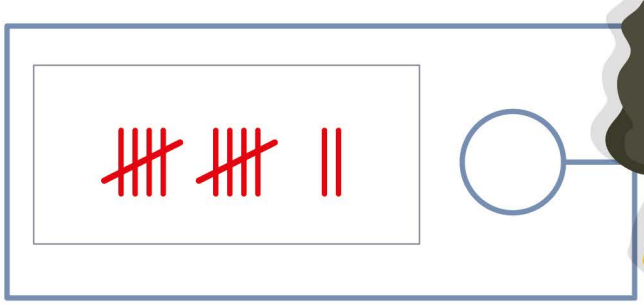

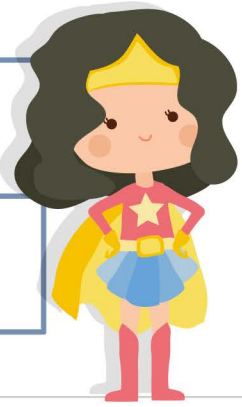

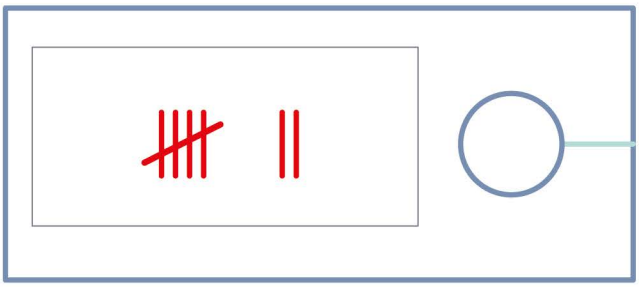

In each set, count and write the corresponding number of tally marks.

© www.mathskills4kids.com

mathskills4kids

Name: ..... Class: .....

Counting to 20

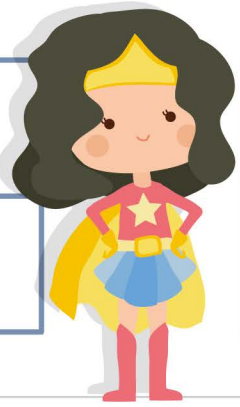

In each set, count and write the corresponding number of tally marks.

15

14

10

13

20

5

12

7

© www.mathskills4kids.com