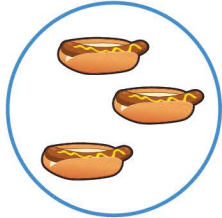



Count equal groups


Fill in the blank to describe the model.




1 group of 3



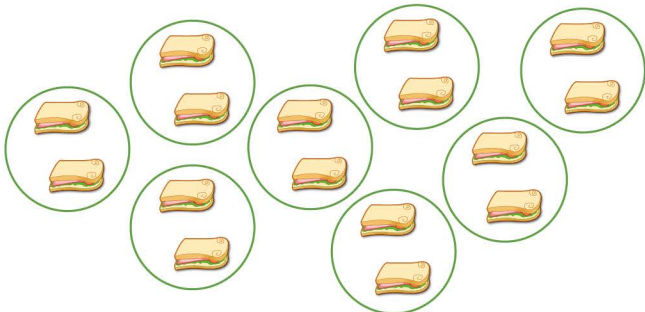
_____ groups of _____



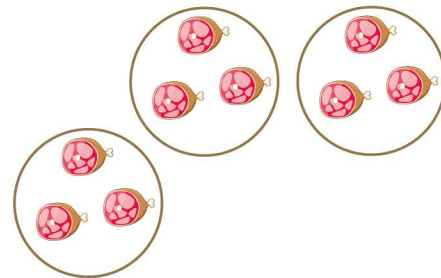
_____ groups of _____




_____ groups of _____



_____ groups of _____



_____ groups of _____



_____ groups of _____



_____ group of _____