Name _____ Date _____

Equal groups - Multiplication sentences

Which multiplication expression describes the model?

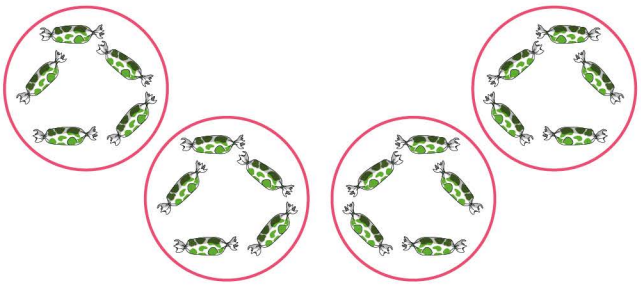

4 x 3 ☐ 4 x 4 ☐ 4 x 5 ☑

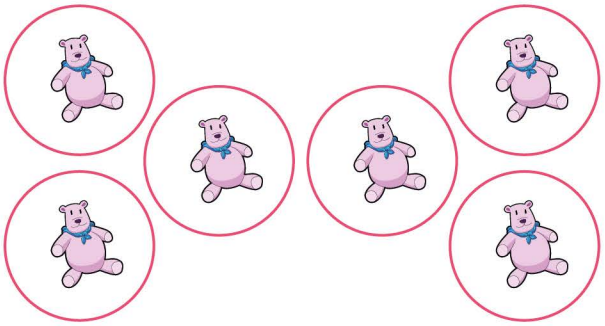

6 x 1 ☐ 1 x 5 ☐ 6 x 5 ☐

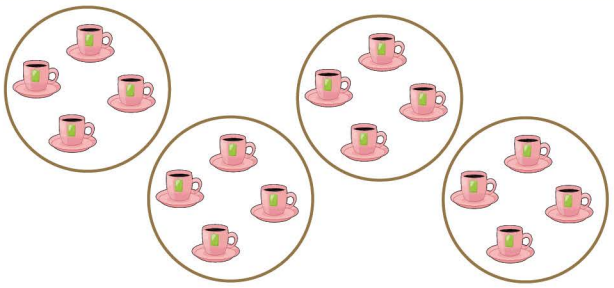

9 x 3 ☐ 7 x 5 ☐ 4 x 4 ☐

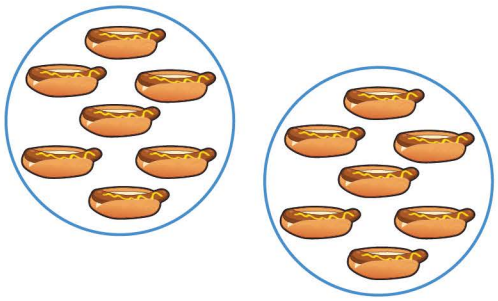

3 x 5 ☐ 2 x 7 ☐ 2 x 6 ☐

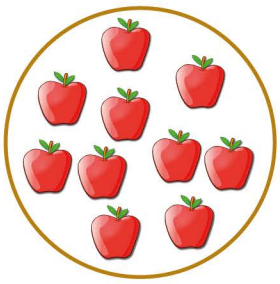

9 x 5 ☐ 1 x 10 ☐ 1 x 9 ☐

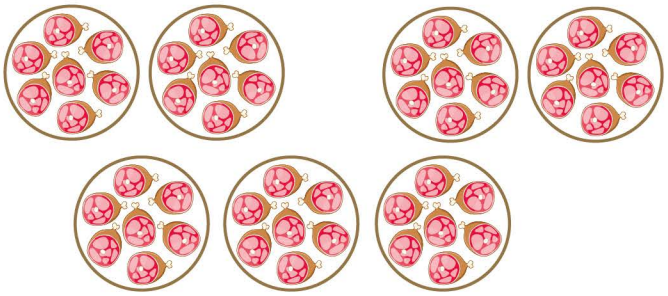

7 x 7 ☐ 8 x 9 ☐ 6 x 6 ☐

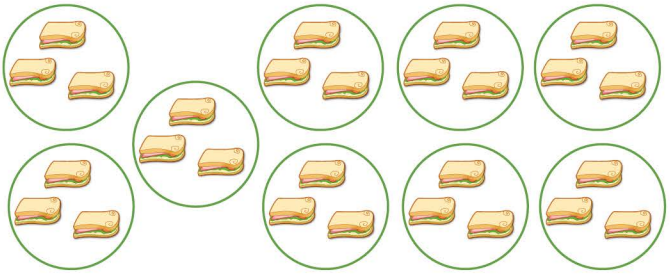

8 x 8 ☐ 9 x 3 ☐ 5 x 9 ☐

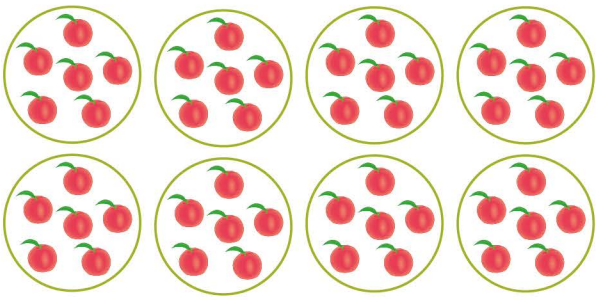

8 x 6 ☐ 9 x 7 ☐ 6 x 10 ☐

https://mathskills4kids.com