Name _____ Date _____

Arrays - Identify multiplication sentences

Which multiplication expression describes the model?

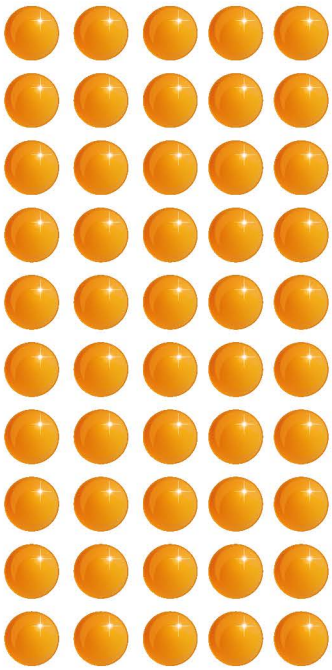

_____ x _____ =

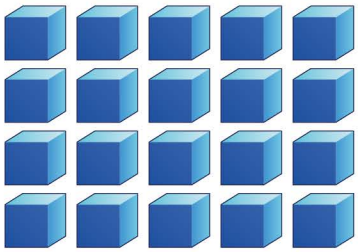

_____ x _____ =

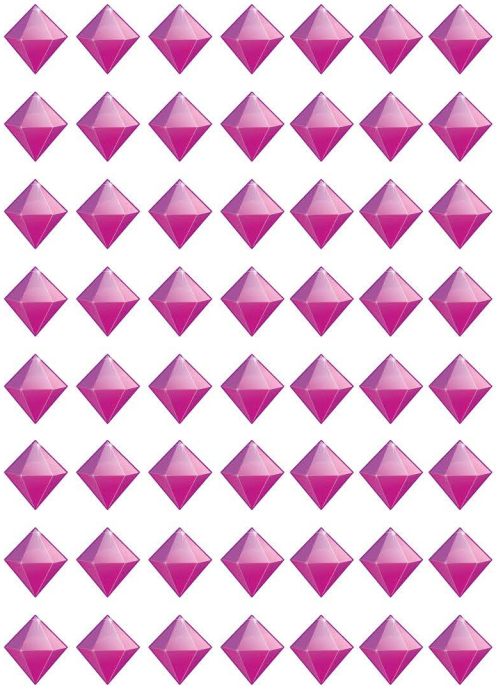

_____ x _____ =

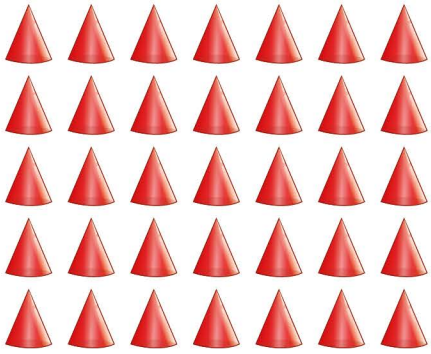

_____ x _____ =

https://mathskills4kids.com