mathskills4kids

Name: ..... Class: .....

Place value models up to 20

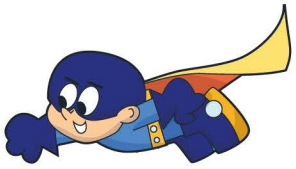

In each set, interprete the model under tens and ones.

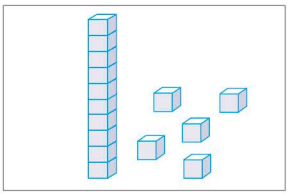

1 tens .....

5 ones .....

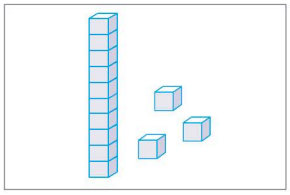

tens .....

ones .....

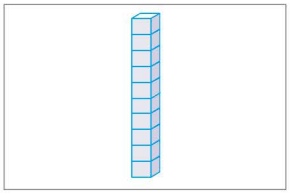

tens .....

ones .....

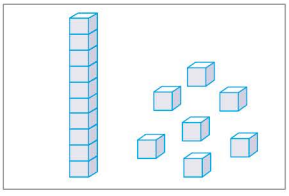

tens .....

ones .....

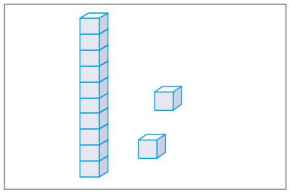

tens .....

ones .....

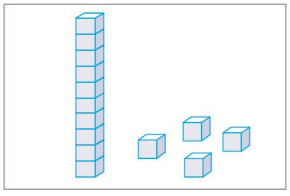

tens .....

ones .....

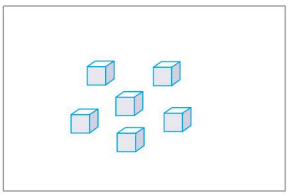

tens .....

ones .....

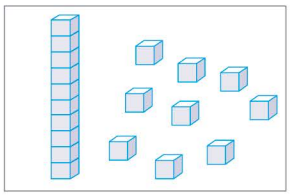

tens .....

ones .....

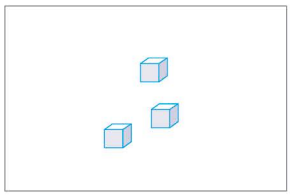

tens .....

ones .....

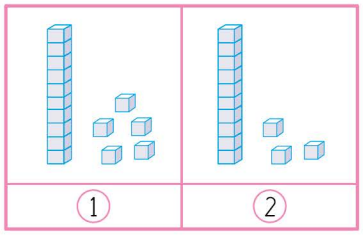

Which model shows 1 tens and 5 ones?

1 2

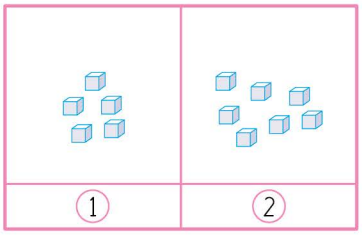

Which model shows 0 tens and 7 ones?

1 2

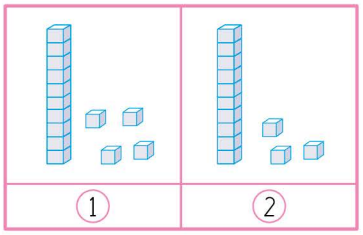

Which model shows 1 tens and 3 ones?

1 2

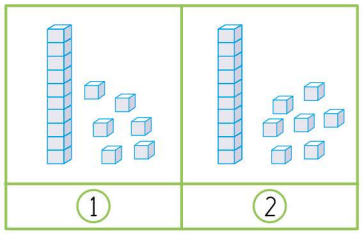

Which model shows 1 tens and 7 ones?

1 2

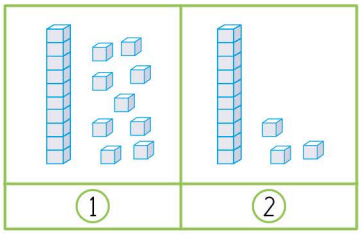

Which model shows 1 tens and 9 ones?

1 2

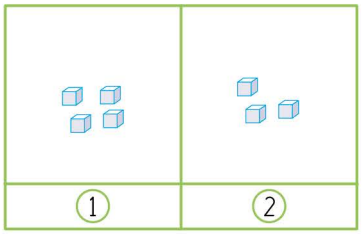

Which model shows 0 tens and 4 ones?

1 2

© www.mathskills4kids.com

mathskills4kids

Name: ..... Class: .....

Place value models up to 20

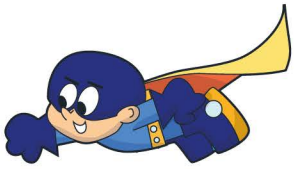

In each set, interprete the model under tens and ones.

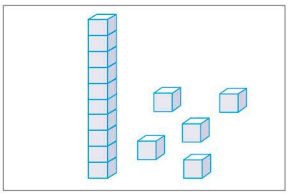

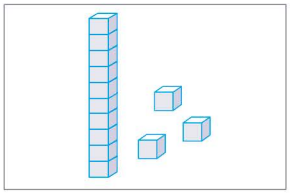

1 tens

5 ones

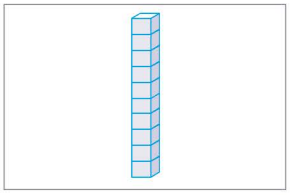

1 tens

3 ones

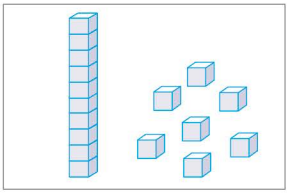

1 tens

0 ones

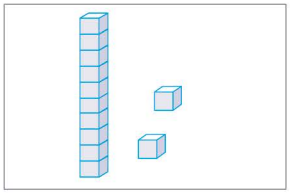

1 tens

7 ones

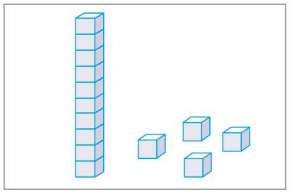

1 tens

2 ones

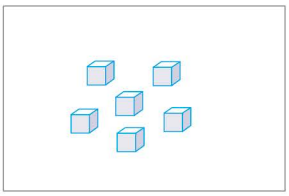

1 tens

4 ones

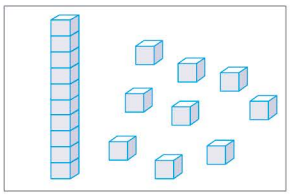

0 tens

6 ones

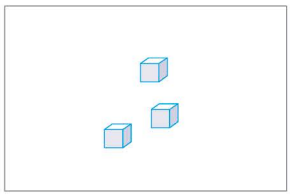

1 tens

9 ones

0 tens

3 ones

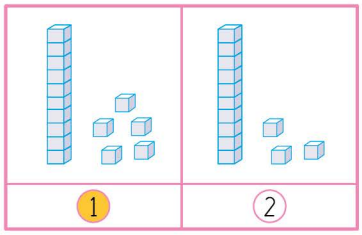

Which model shows 1 tens and 5 ones?

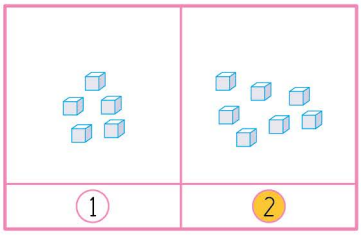

Which model shows 0 tens and 7 ones?

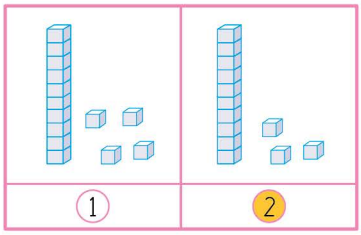

Which model shows 1 tens and 3 ones?

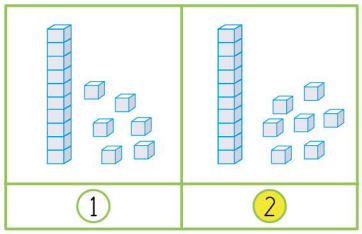

Which model shows 1 tens and 7 ones?

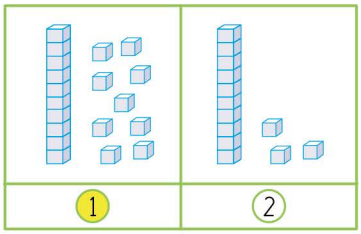

Which model shows 1 tens and 9 ones?

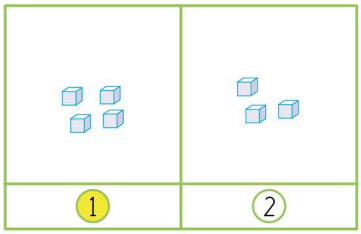

Which model shows 0 tens and 4 ones?

© www.mathskills4kids.com