mathskills4kids

Name: ..... Class: .....

Complete the graph

In each case, observe and fill in the corresponding number of elements in the graph.
The first example will guide you to complete the following exercises.

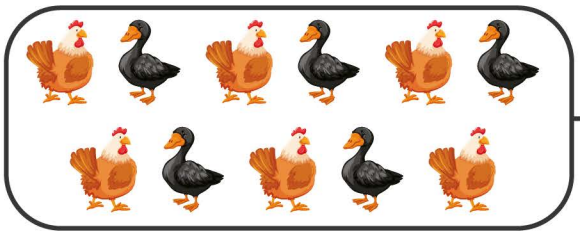

- In Esly's farm, there are many animals; parrots, pigs, hens and ducks.

	ducks	X	X	X	X	X		
	hens	X	X	X	X	X	X	

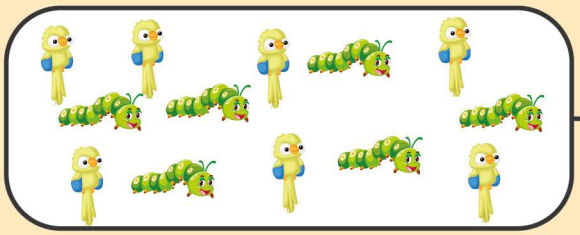

- Every morning, Harry's garden is saturated with many animals. This morning, we noticed some species of butterfly, caterpillars and birds.

	birds							
	caterpillar							

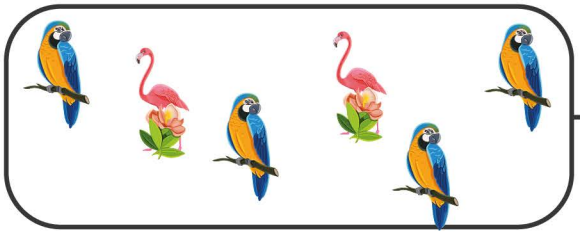

- Clara has a beautiful house with funny animals. There are some parrots and flamengos.

	flamengos							
	parrots							

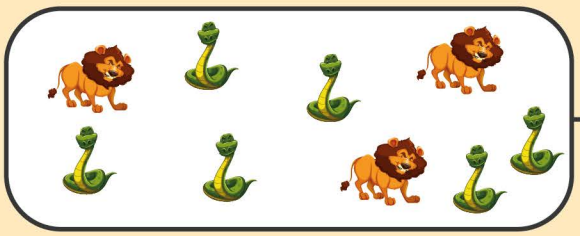

- The biggest zoo in our city has lions and snakes.

	snakes							
	lions							

© www.mathskills4kids.com

mathskills4kids

Name: ..... Class: .....

Complete the graph

In each case, observe and fill in the corresponding number of elements in the graph.
The first example will guide you to complete the following exercises.

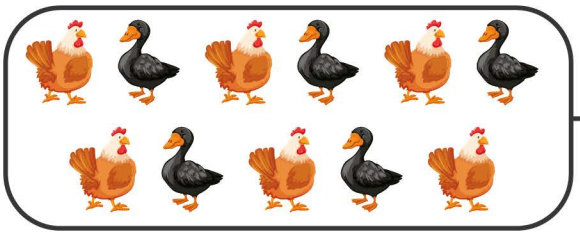

- In Esly's farm, there are many animals; parrots, pigs, hens and ducks.

	ducks	X	X	X	X	X		
	hens	X	X	X	X	X	X	

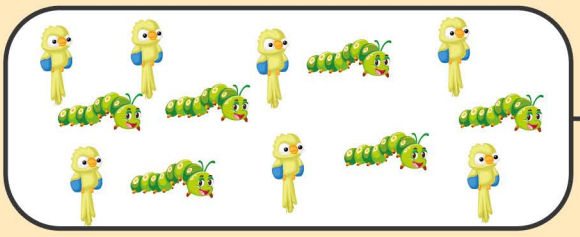

- Every morning, Harry's garden is saturated with many animals. This morning, we noticed some species of butterfly, caterpillars and birds.

	birds	X	X	X	X	X	X	X
	caterpillar	X	X	X	X	X	X	

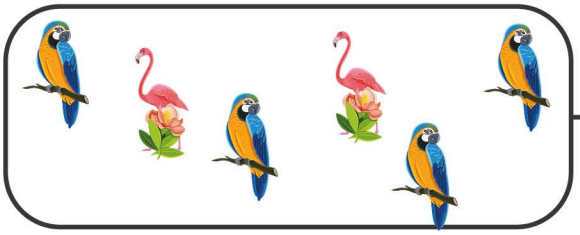

- Clara has a beautiful house with funny animals. Some are parrots and flamengos.

	flamengos	X	X					
	parrots	X	X	X	X			

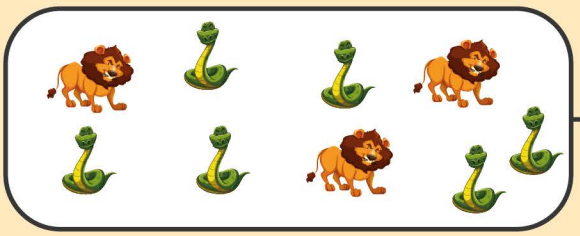

- The biggest zoo in our city has lions and snakes.

	snakes	X	X	X	X	X	X	
	lions	X	X	X				

© www.mathskills4kids.com