mathskills4kids

Name: ..... Class: .....

# Addition with cubes: Up to 10

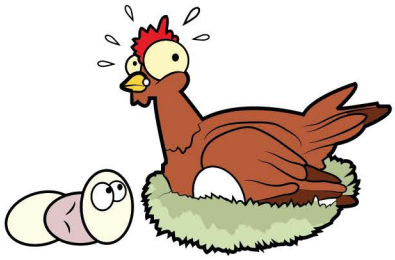

In each case, add and write the correct number of objects.

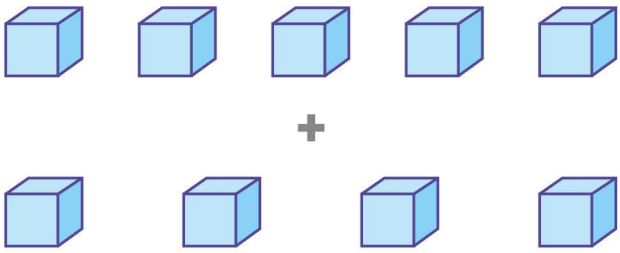

5 + 4 = .....

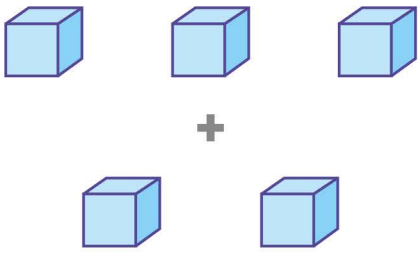

3 + 2 = .....

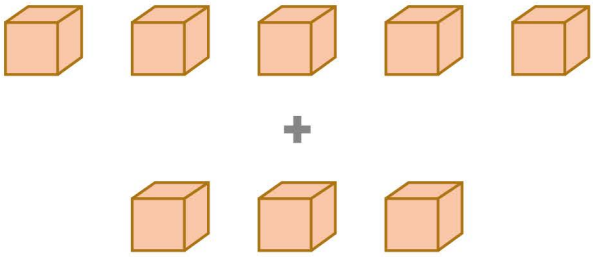

5 + 3 = .....

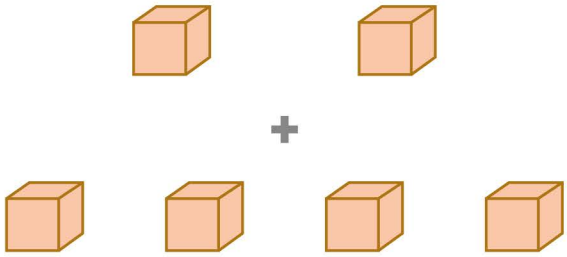

2 + 4 = .....

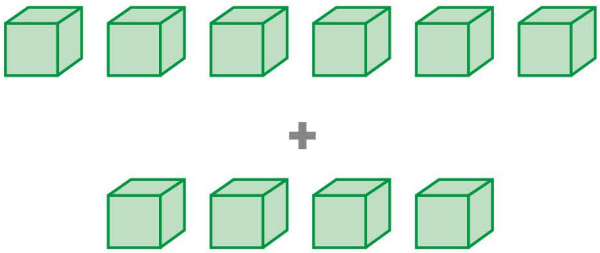

6 + 4 = .....

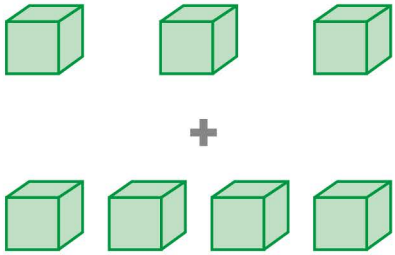

4 + 4 = .....

© www.mathskills4kids.com

mathskills4kids

Name: ..... Class: .....

# Addition with cubes: Up to 10

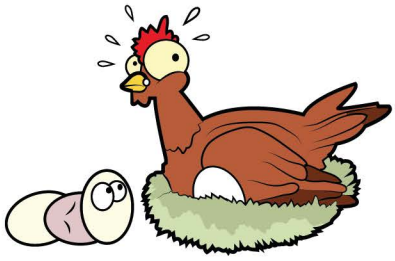

In each case, add and write the correct number of objects.

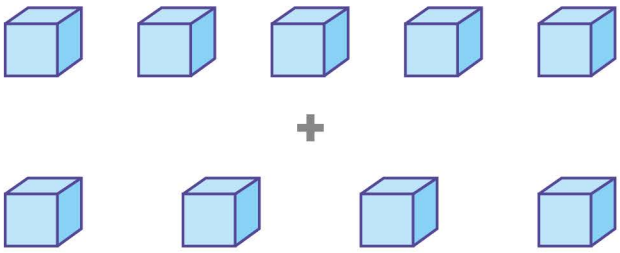

5 + 4 = 9

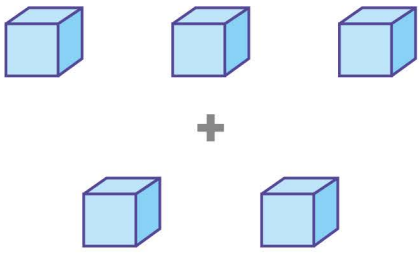

3 + 2 = 5

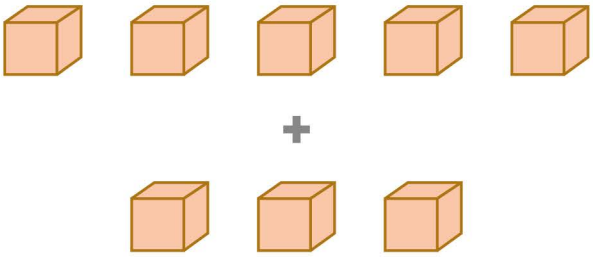

5 + 3 = 8

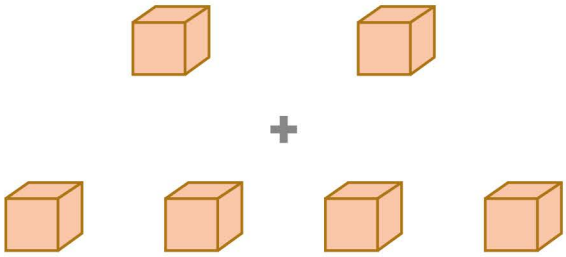

2 + 4 = 6

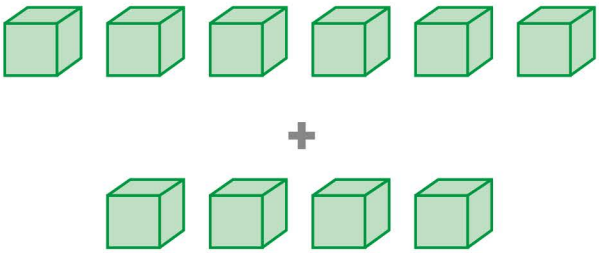

6 + 4 = 10

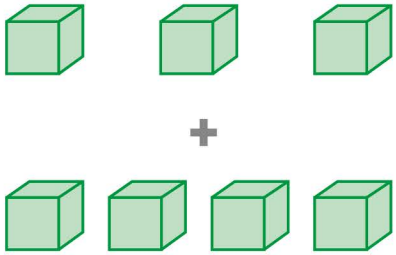

3 + 4 = 7

© www.mathskills4kids.com