mathskills4kids

Name: ..... Class: .....

Simple fractions - Represent

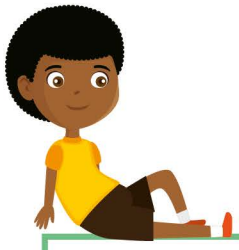

In each case, shade the shapes with given fractions below.
(follow the example).

$\frac{1}{4}$

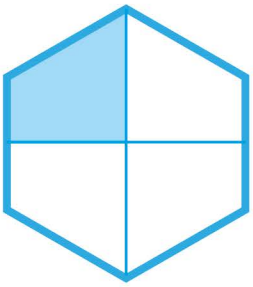

$\frac{1}{3}$

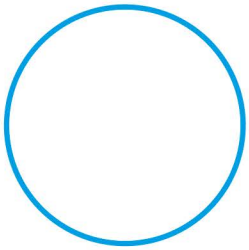

$\frac{3}{4}$

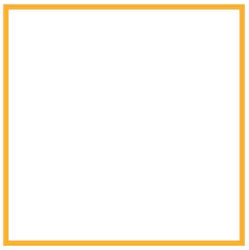

$\frac{1}{2}$

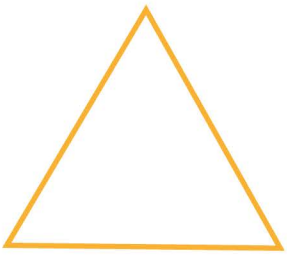

$\frac{2}{3}$

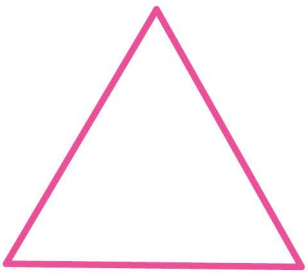

$\frac{2}{4}$

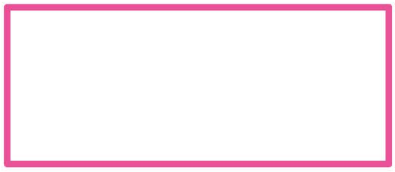

© www.mathskills4kids.com

mathskills4kids

Name: ..... Class: .....

Simple fractions - Represent

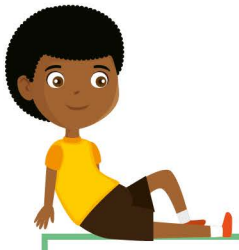

In each case, shade the shapes with given fractions below.
(follow the example).

$\frac{1}{4}$

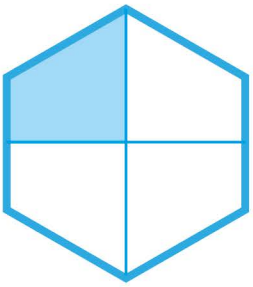

$\frac{1}{3}$

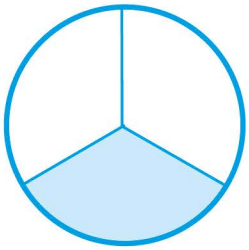

$\frac{3}{4}$

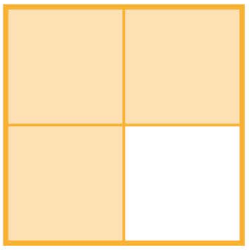

$\frac{1}{2}$

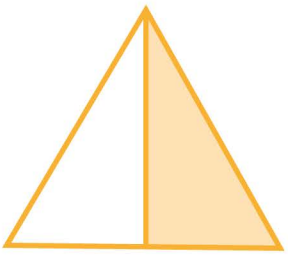

$\frac{2}{3}$

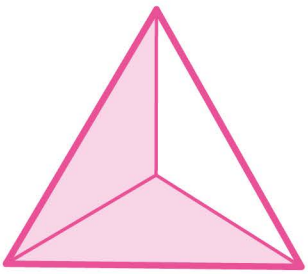

$\frac{2}{4}$

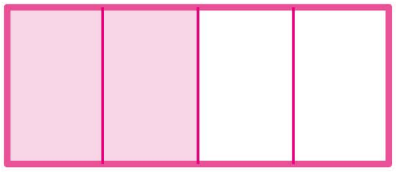

© www.mathskills4kids.com