mathskills4kids

Name: ..... Class: .....

# How to put numbers up to 1000 in order

**1. Write the following numbers from largest to smallest.**

**a.**

675

320

942

123

100

942

**b.**

571

836

91

503

920

**c.**

31

96

410

369

70

**2. Write the following numbers from smallest to largest.**

**a.**

119

1,000

208

21

2

2

**b.**

79

788

526

367

148

**c.**

536

449

507

519

576

© http://mathskills4kids.com

Solution

mathskills4kids

Name: ..... Class: .....

# How to put numbers up to 1000 in order

**1. Write the following numbers from largest to smallest.**

**a.**

| | |
|---|---|
| 675 | **942** |
| 320 | **675** |
| 942 | **320** |
| 123 | **123** |
| 100 | **100** |

**b.**

| | |
|---|---|
| 571 | **920** |
| 836 | **836** |
| 91 | **571** |
| 503 | **503** |
| 920 | **91** |

**c.**

| | |
|---|---|
| 31 | **410** |
| 96 | **369** |
| 410 | **96** |
| 369 | **70** |
| 70 | **31** |

**2. Write the following numbers from smallest to largest.**

**a.**

| | |
|---|---|
| 119 | **2** |
| 1,000 | **21** |
| 208 | **119** |
| 21 | **208** |
| 2 | **1,000** |

**b.**

| | |
|---|---|
| 79 | **79** |
| 788 | **148** |
| 526 | **367** |
| 367 | **526** |
| 148 | **788** |

**c.**

| | |
|---|---|
| 536 | **449** |
| 449 | **507** |
| 507 | **519** |
| 519 | **536** |
| 576 | **576** |

© http://mathskills4kids.com