mathskills4kids

Name: ..... Class: .....

Position: inside and outside

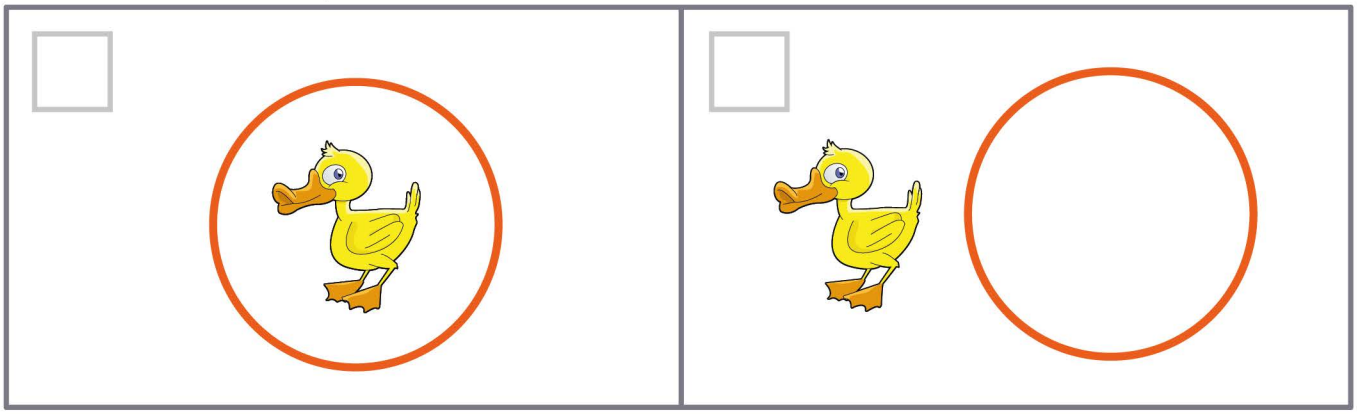

Which picture shows the duck inside the circle ?

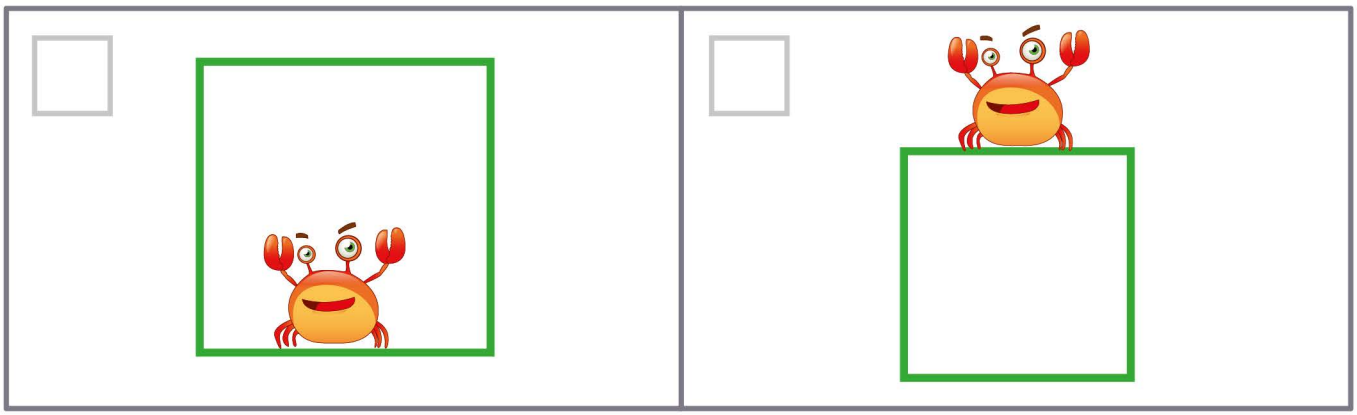

Which picture shows the crab outside the square ?

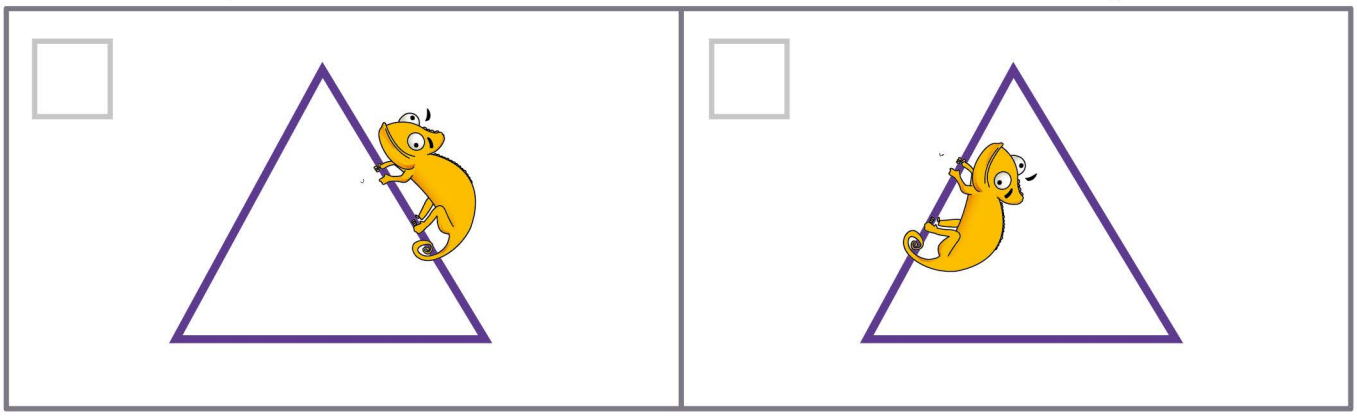

Which picture shows the chameleon outside the triangle ?

© www.mathskills4kids.com

mathskills4kids

Name: ..... Class: .....

Position: inside and outside

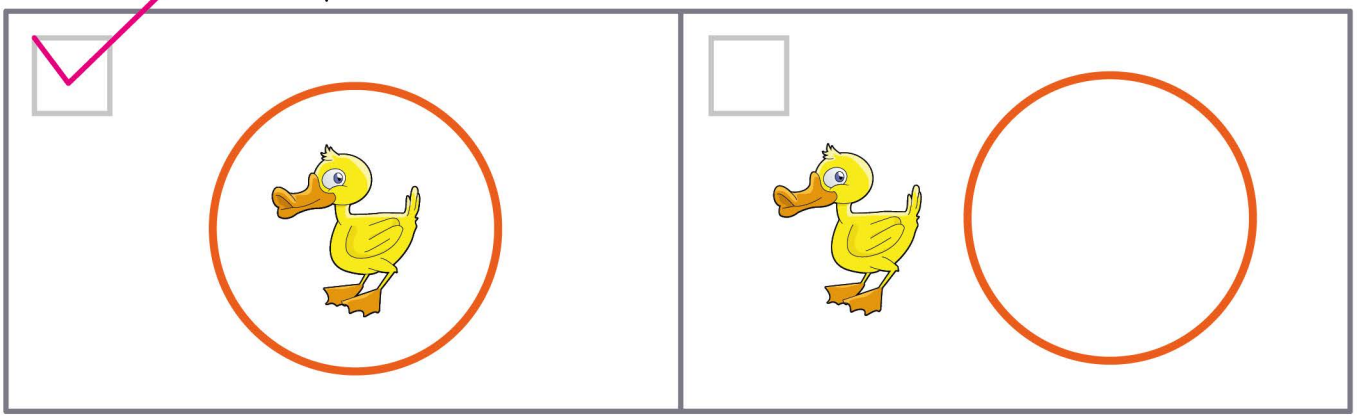

Which picture shows the duck inside the circle ?

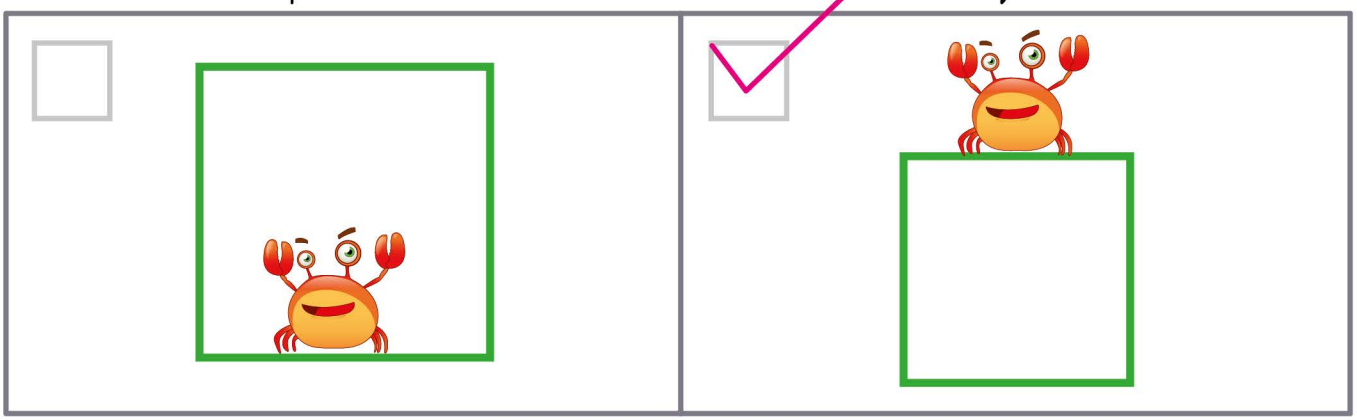

Which picture shows the crab outside the square ?

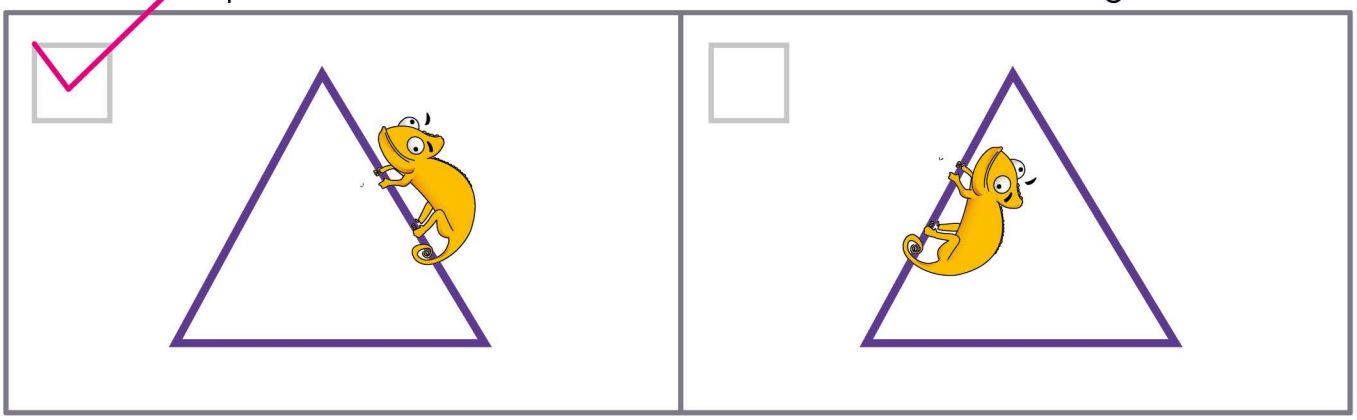

Which picture shows the chameleon outside the triangle ?

© www.mathskills4kids.com