mathskills4kids

Name: ..... Class: .....

# Count sides and coners

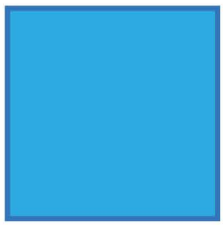

How many coners does this shape have ?
Color the rigth number.

| |
|---|
| 5 |
| 4 |
| 2 |

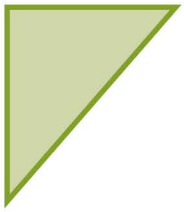

How many coners does this shape have ?
Color the rigth number.

| |
|---|
| 3 |
| 5 |
| 1 |

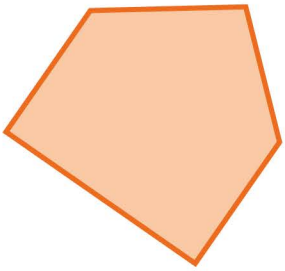

How many side does this shape have ?
Color the rigth number.

| |
|---|
| 5 |
| 8 |
| 6 |

© www.mathskills4kids.com

mathskills4kids

Name: ..... Class: .....

# Count sides and coners

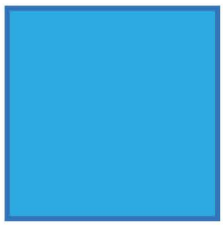

How many coners does this shape have ?
Color the rigth number.

5
4
2

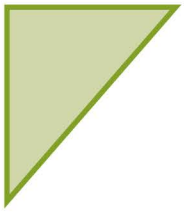

How many coners does this shape have ?
Color the rigth number.

3
5
1

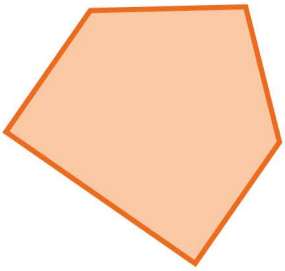

How many side does this shape have ?
Color the rigth number.

5
8
6

© www.mathskills4kids.com