mathskills4kids

Name: ..... Class: .....

Identify symmetry

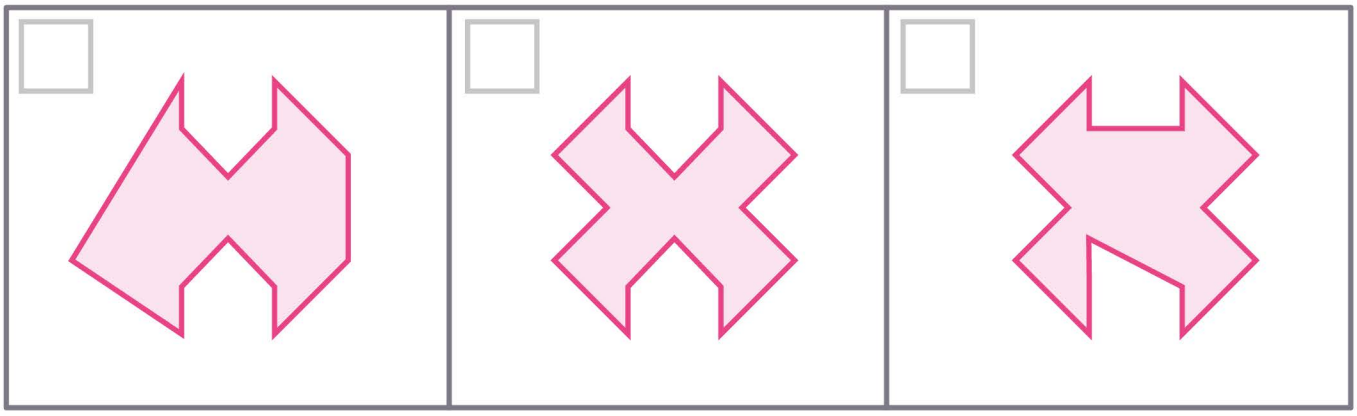

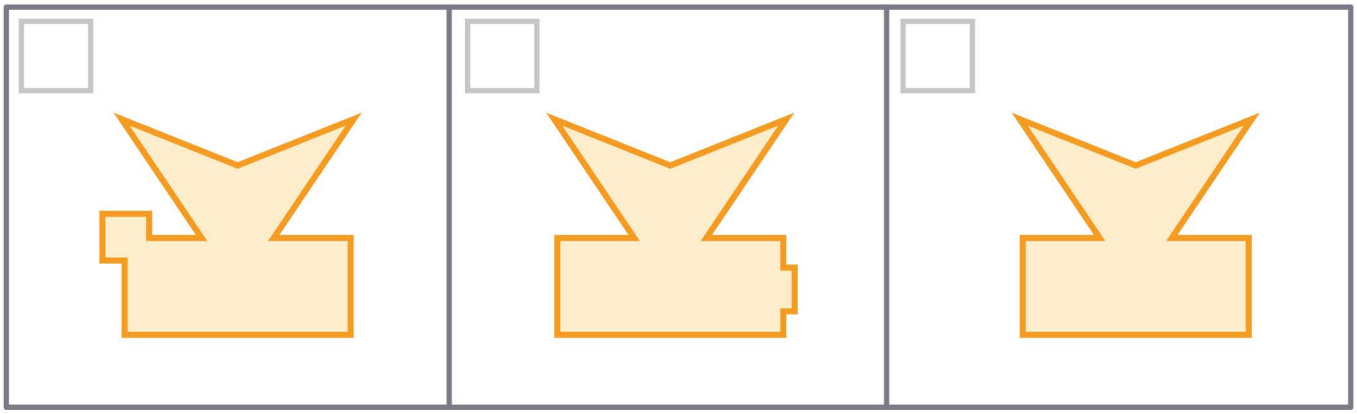

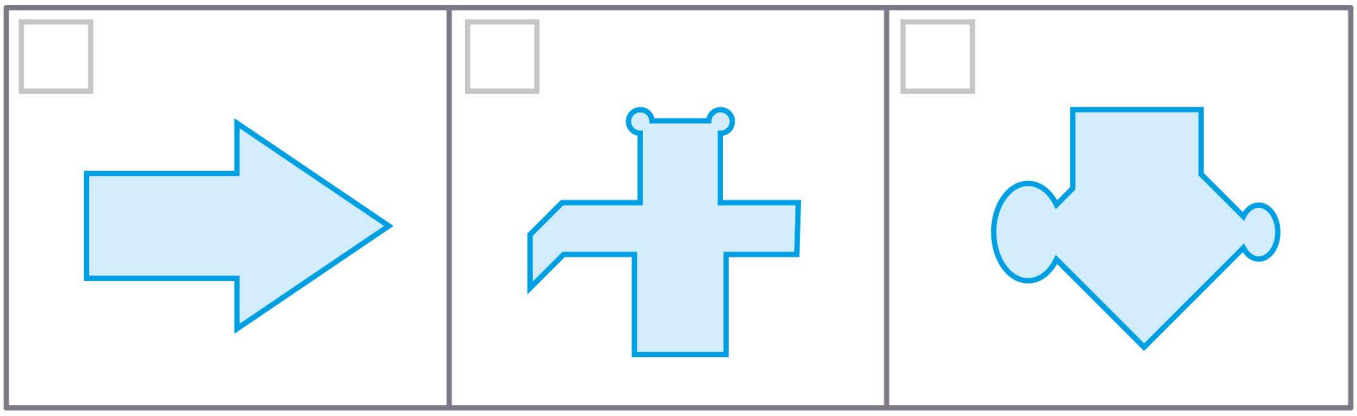

In each case, tick the picture which have symmetry.

© www.mathskills4kids.com

mathskills4kids

Name: ..... Class: .....

Identify symmetry

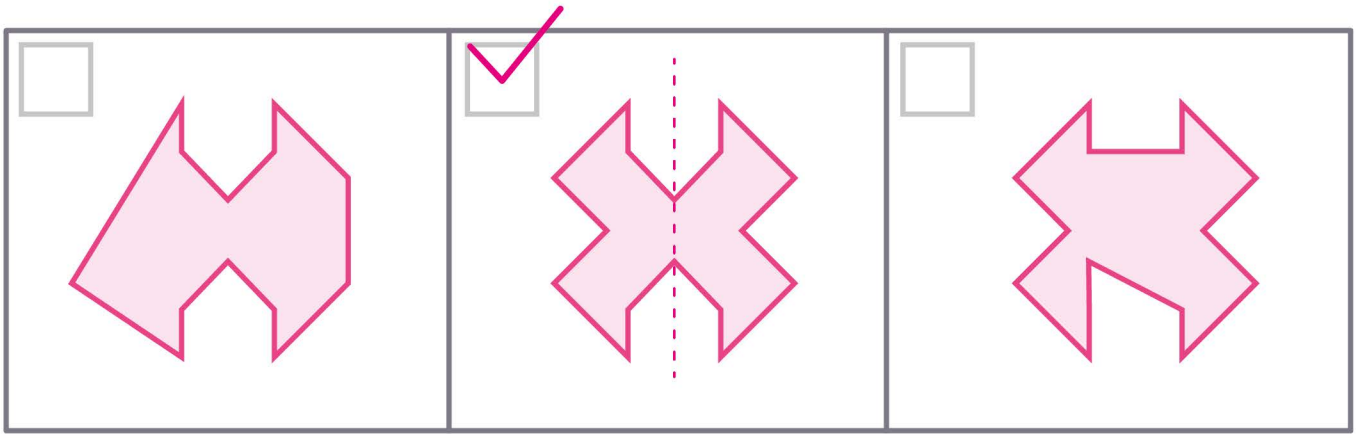

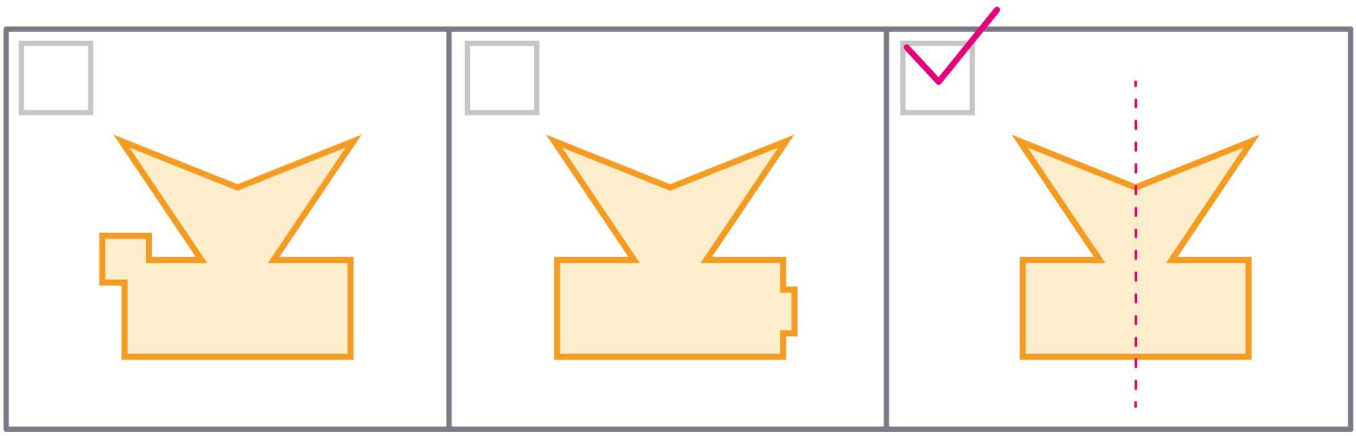

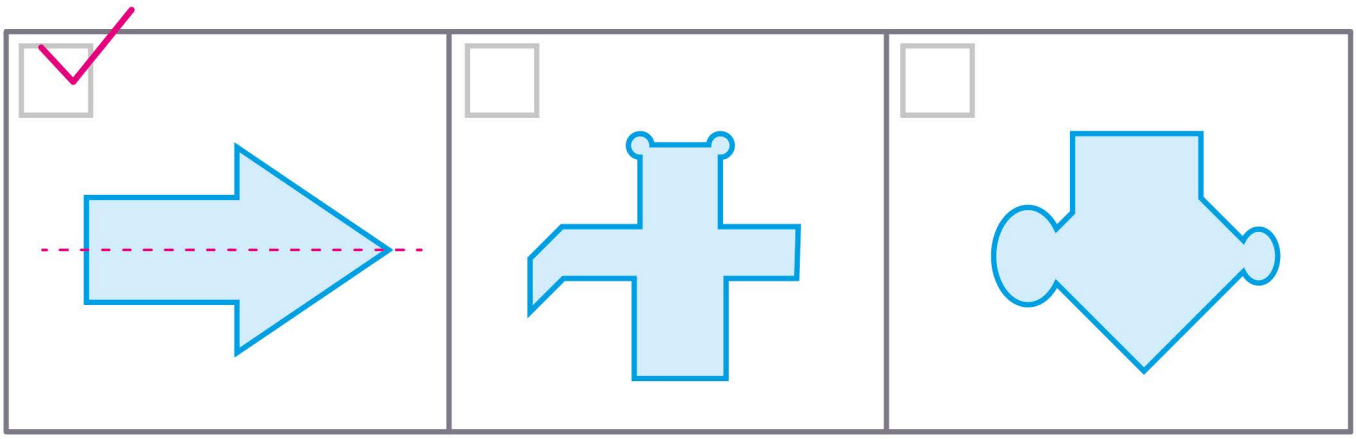

In each case, tick the picture which have symmetry.

© www.mathskills4kids.com