Name: ..... Class: .....

Line of symmetry

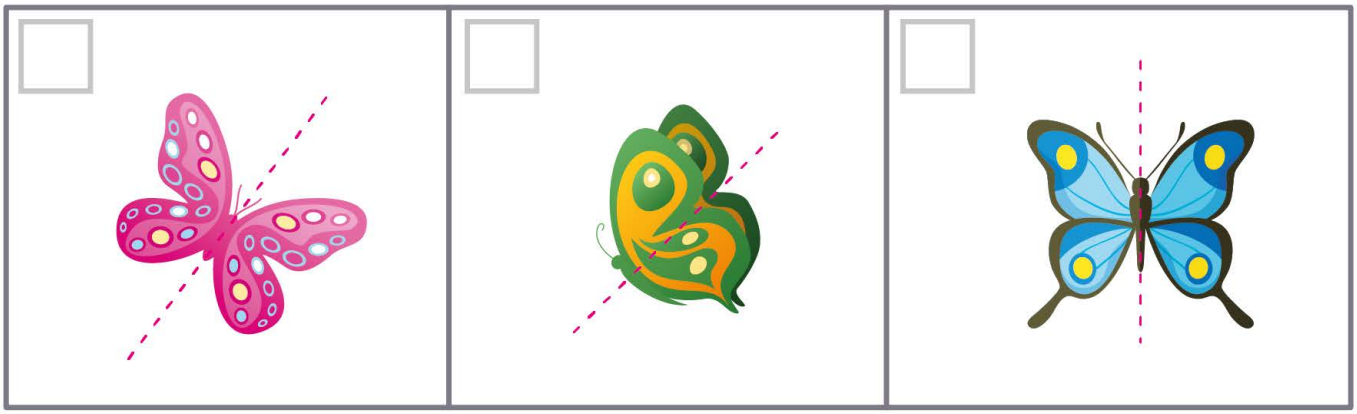

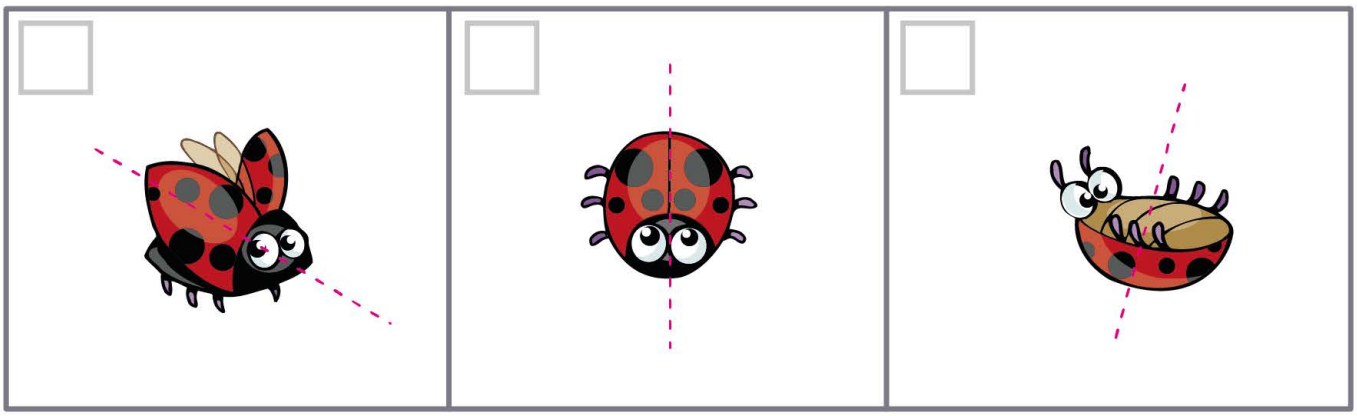

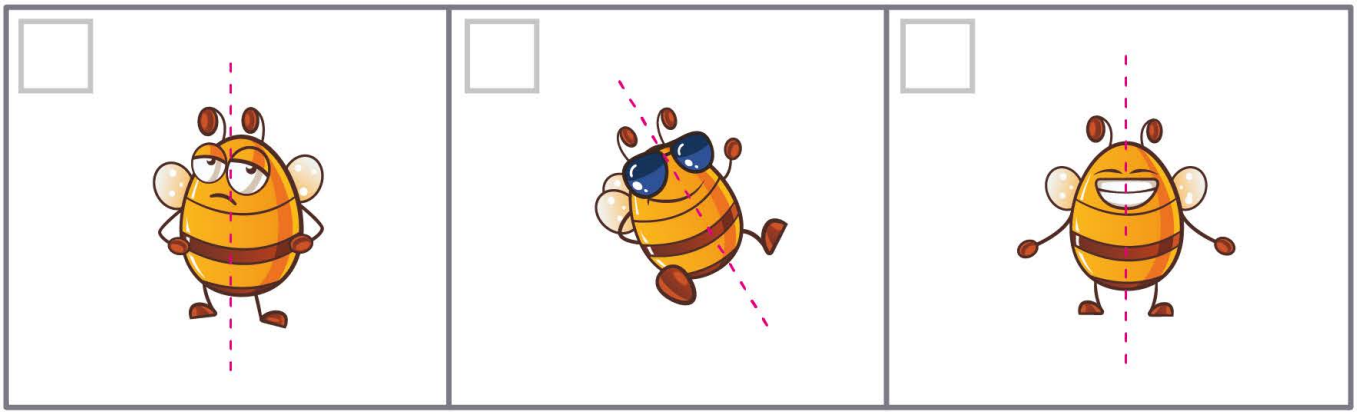

In each case, tick the picture if the dotted line is a line of symmetry.

© www.mathskills4kids.com

Solution

mathskills4kids

Name: ..... Class: .....

Line of symmetry

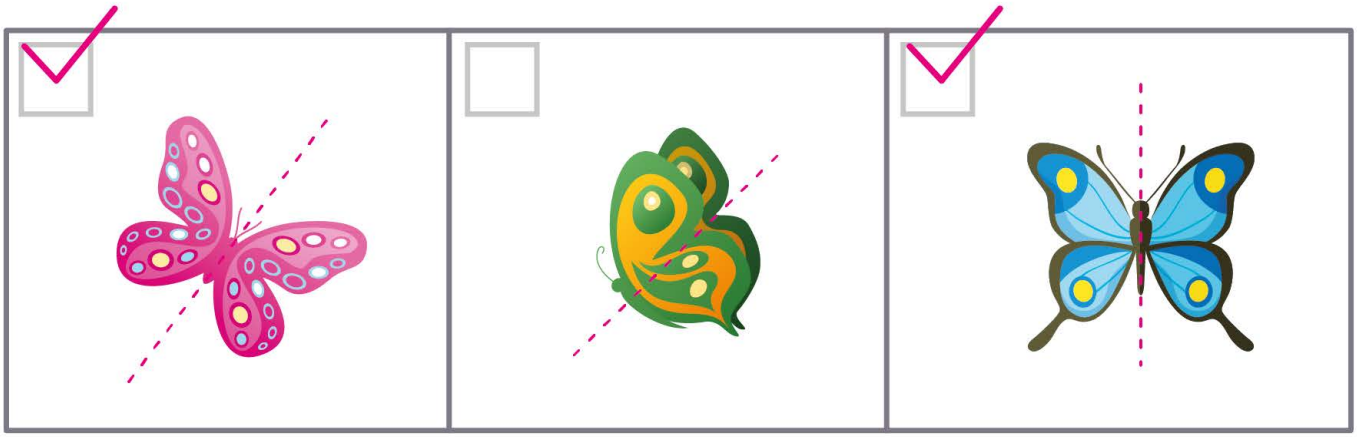

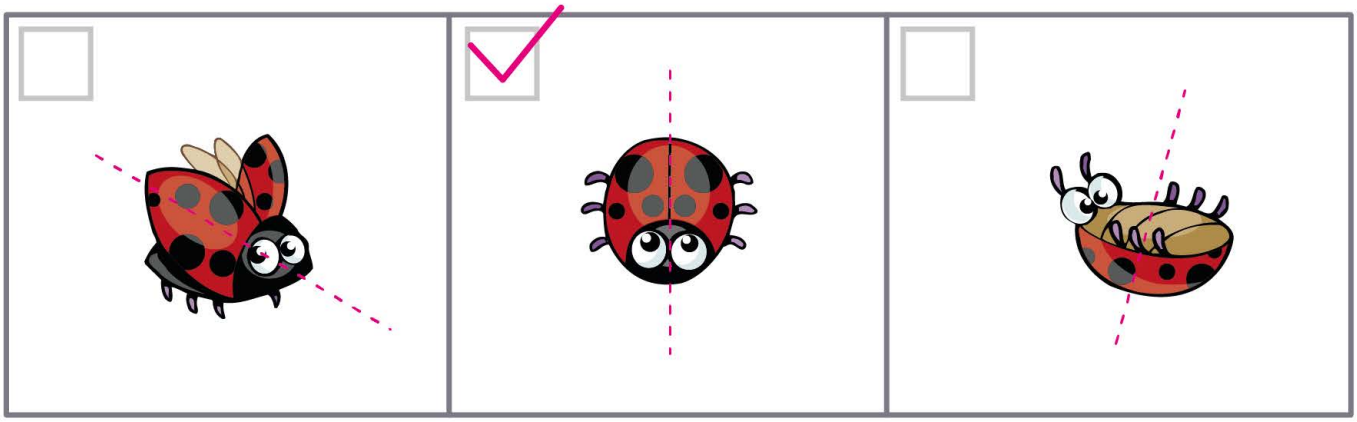

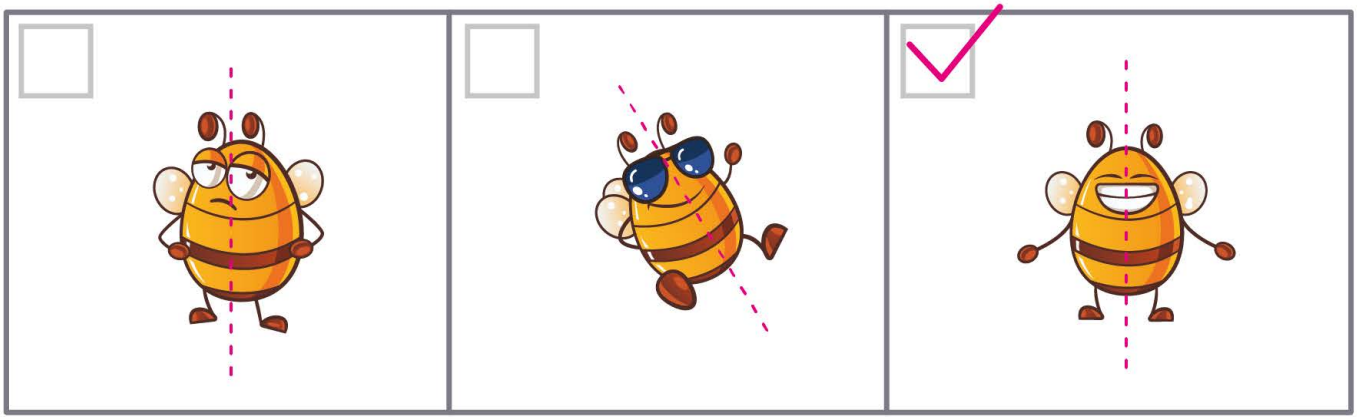

In each case, tick the picture if the dotted line is a line of symmetry.

© www.mathskills4kids.com