mathskills4kids

Name: ..... Class: .....

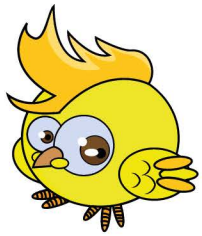

# Addition up to 10

How do you make 8 ? - Circle the correct addition sentence.

5 + 2 | 3 + 3 | 2 + 2

4 + 3 | 5 + 3

How do you make 5 ? - Circle the correct addition sentence.

3 + 1 | 2 + 5 | 1 + 4

6 + 2 | 5 + 1

How do you make 10 ? - Circle the correct addition sentence.

5 + 4 | 2 + 8 | 4 + 4

2 + 7 | 6 + 3

© www.mathskills4kids.com

mathskills4kids

Name: ..... Class: .....

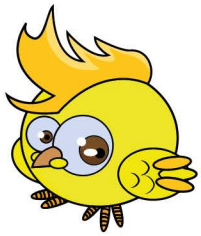

# Addition up to 10

How do you make 8 ? - Circle the correct addition sentence.

5 + 2 | 3 + 3 | 2 + 2

4 + 3 | 5 + 3

How do you make 5 ? - Circle the correct addition sentence.

3 + 1 | 2 + 5 | 1 + 4

6 + 2 | 5 + 1

How do you make 10 ? - Circle the correct addition sentence.

5 + 4 | 2 + 8 | 4 + 4

2 + 7 | 6 + 3

© www.mathskills4kids.com