Name _____ Date _____

# Count equal groups

Fill in the blank to describe the model.

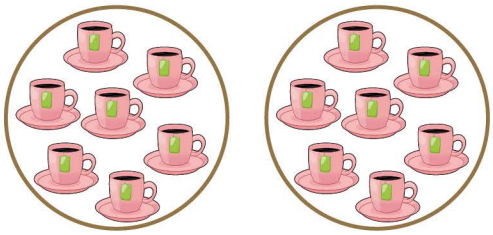

2 groups of 7

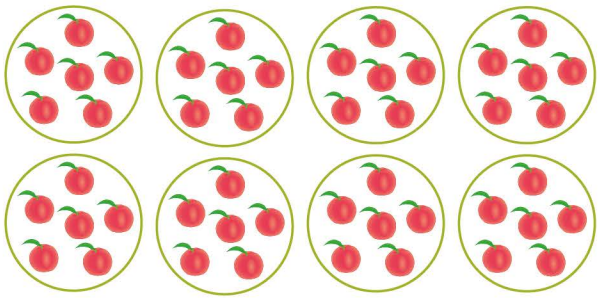

_____ groups of _____

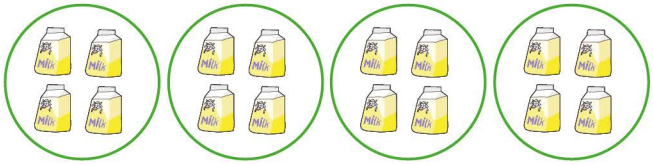

_____ groups of _____

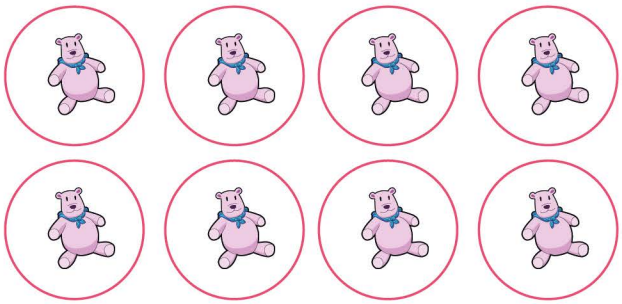

_____ groups of _____

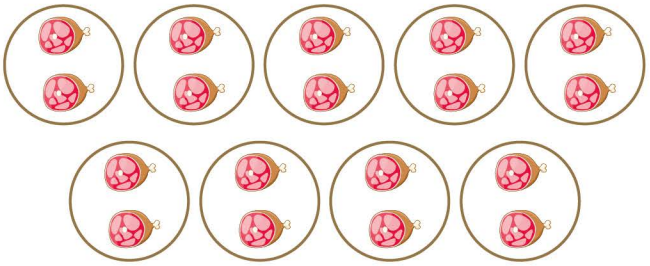

_____ groups of _____

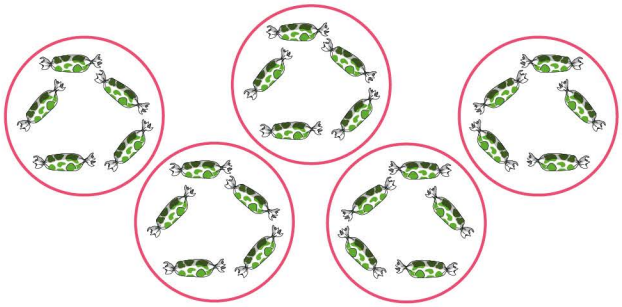

_____ groups of _____

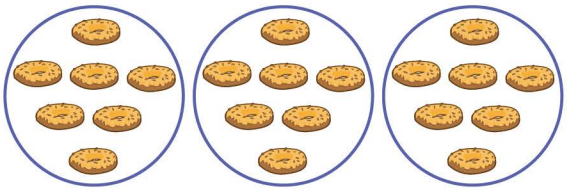

_____ group of _____

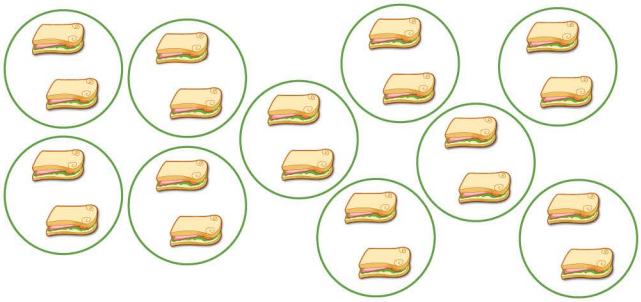

_____ groups of _____

https://mathskills4kids.com