Name _____ Date _____

Arrays - Identify multiplication sentences

Which multiplication expression describes the model?

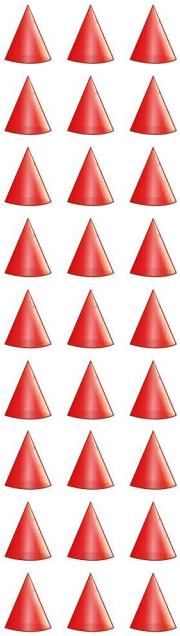

9 x 2 ☐ 10 x 3 ☐ 9 x 3 ☐

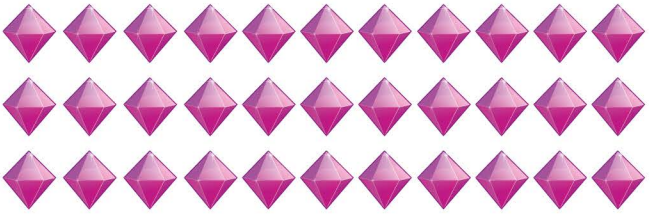

3 x 9 ☐ 3 x 11 ☐ 9 x 9 ☐

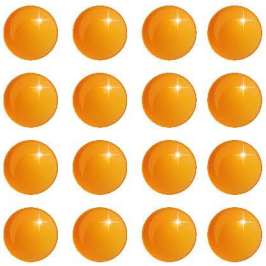

4 x 4 ☐ 5 x 5 ☐ 3 x 4 ☐

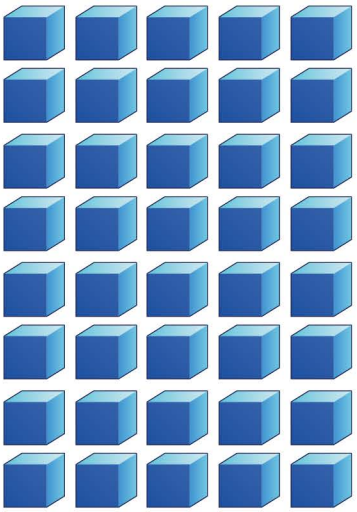

8 x 6 ☐ 7 x 6 ☐ 8 x 5 ☐

https://mathskills4kids.com